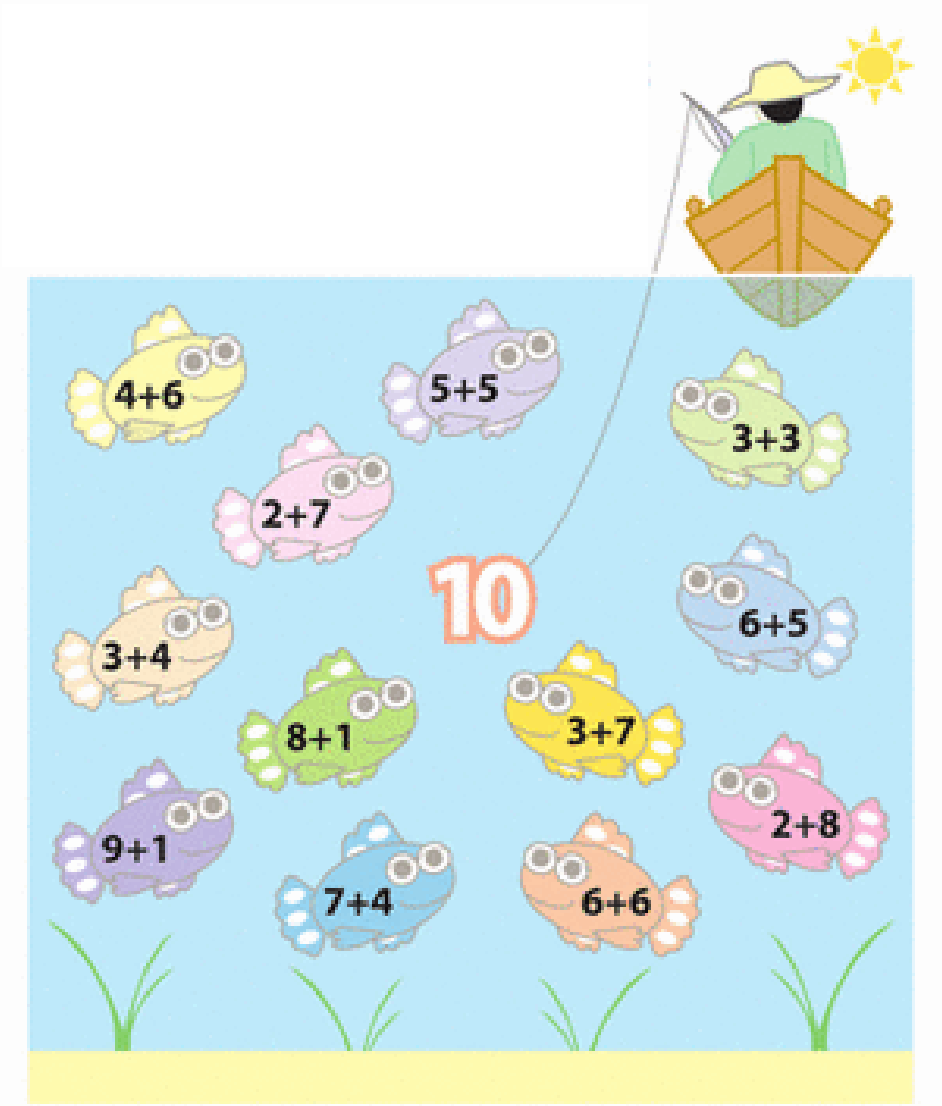

Veiddu alla fiska sem eru = 10

Stærðfræði

38

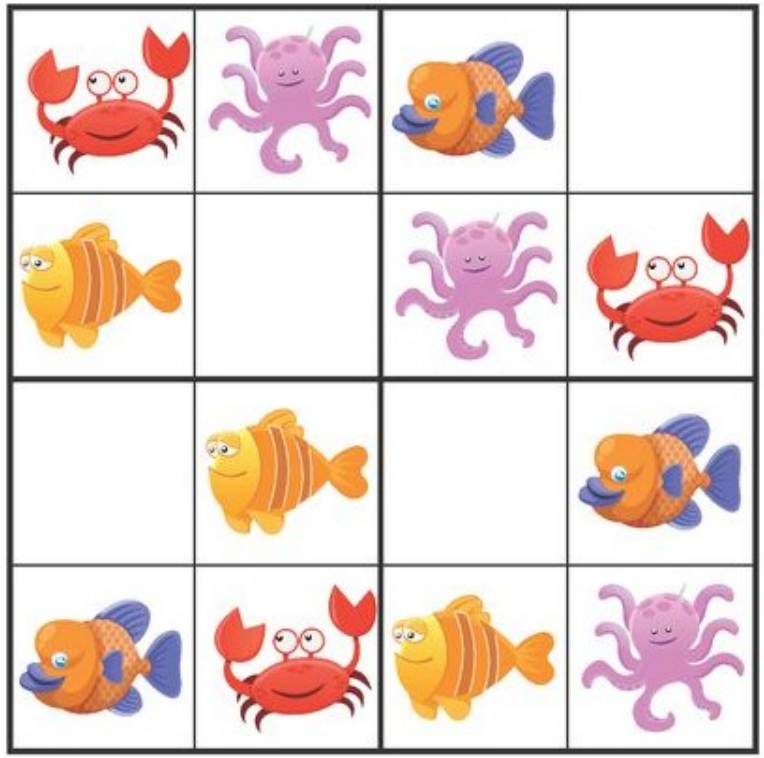

Nafn: _____

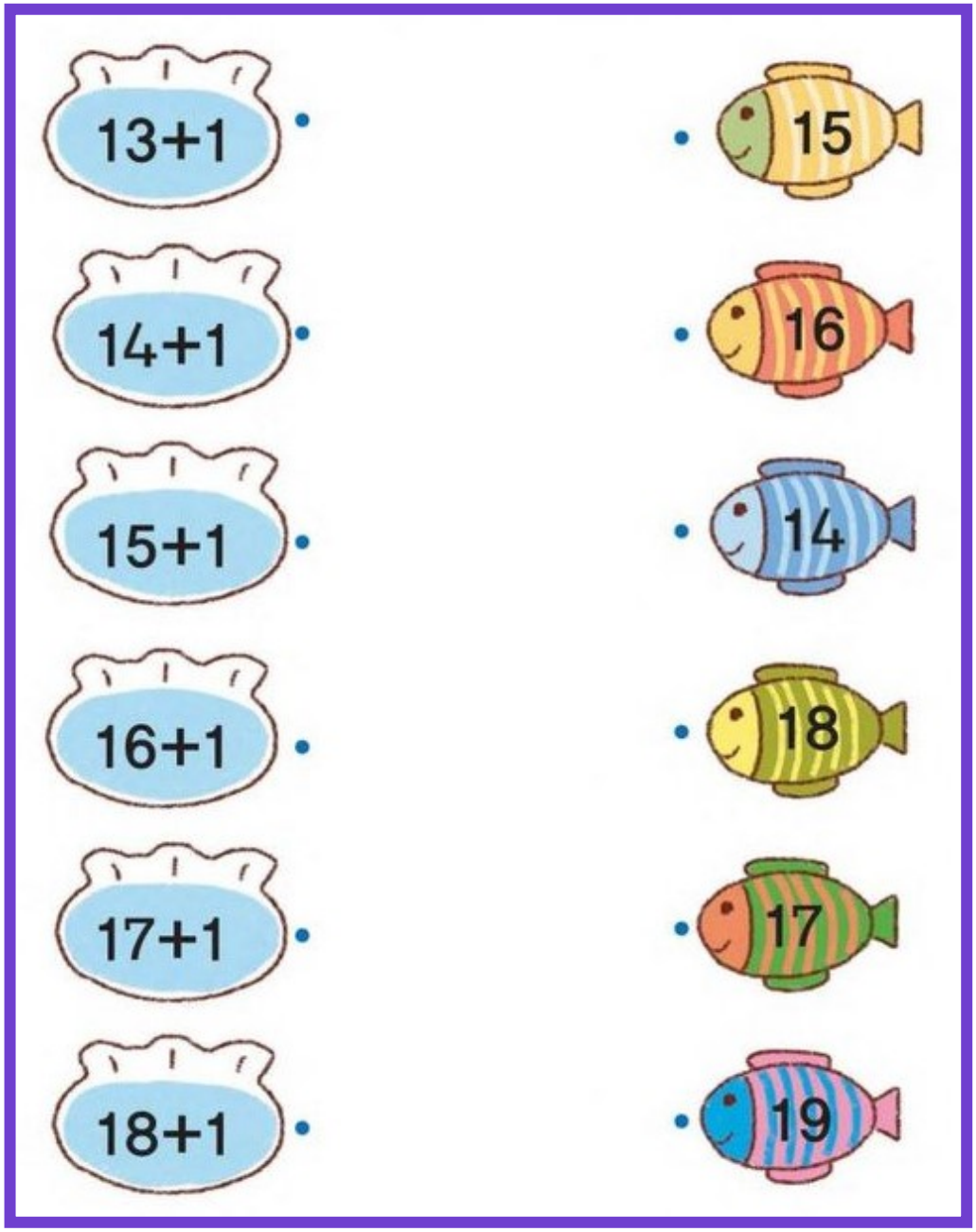
13+1
14+1
15+1
16+1
17+1
18+1
15
16
14
18
17
19

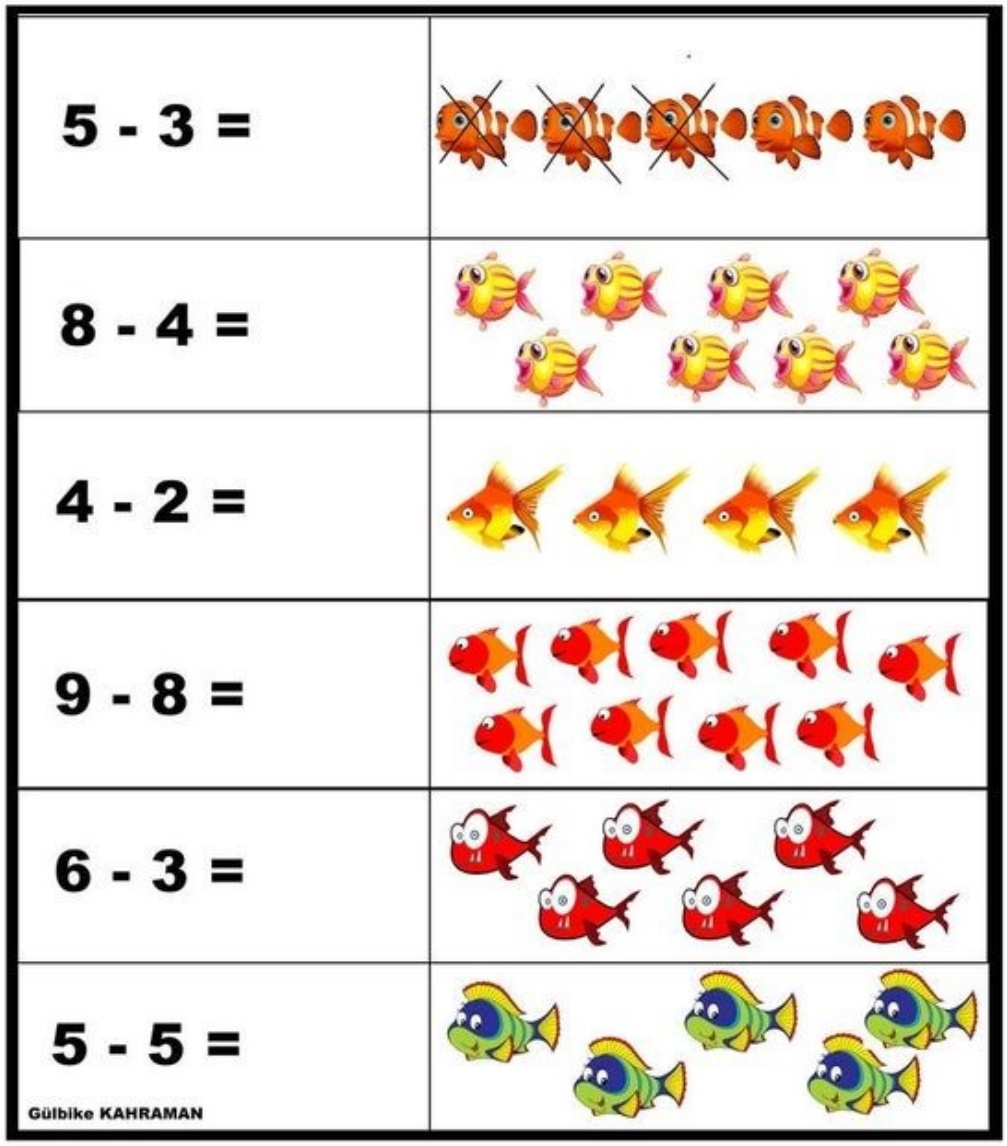
5 - 3 =
8 - 4 =
4 - 2 =
9 - 8 =
6 - 3 =
5 - 5 =
Gülbike KAHRAMAN

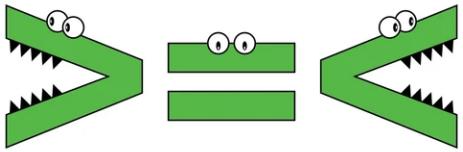

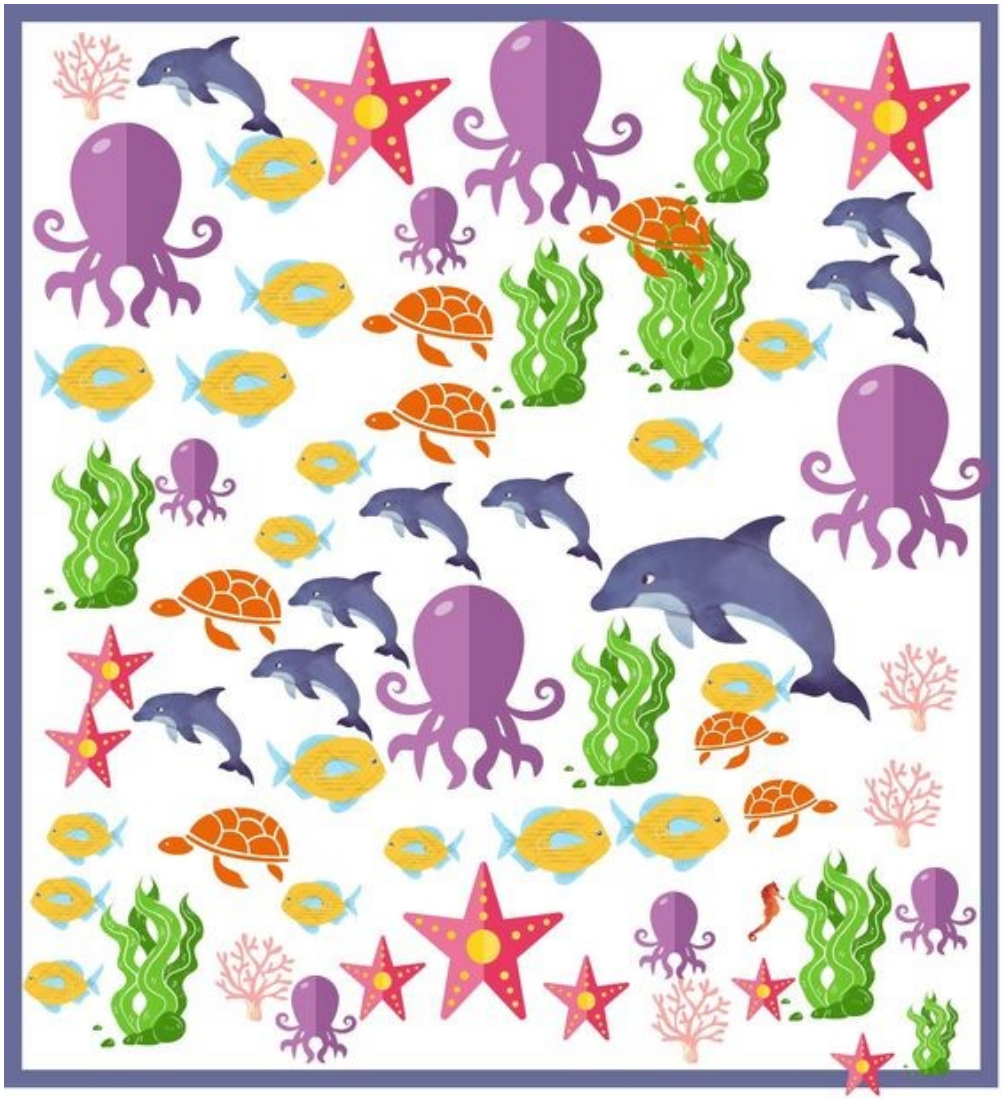

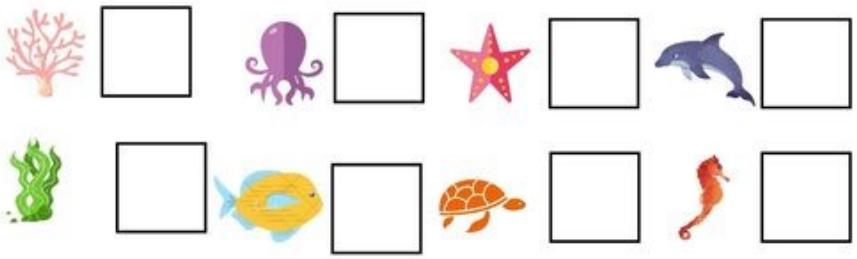

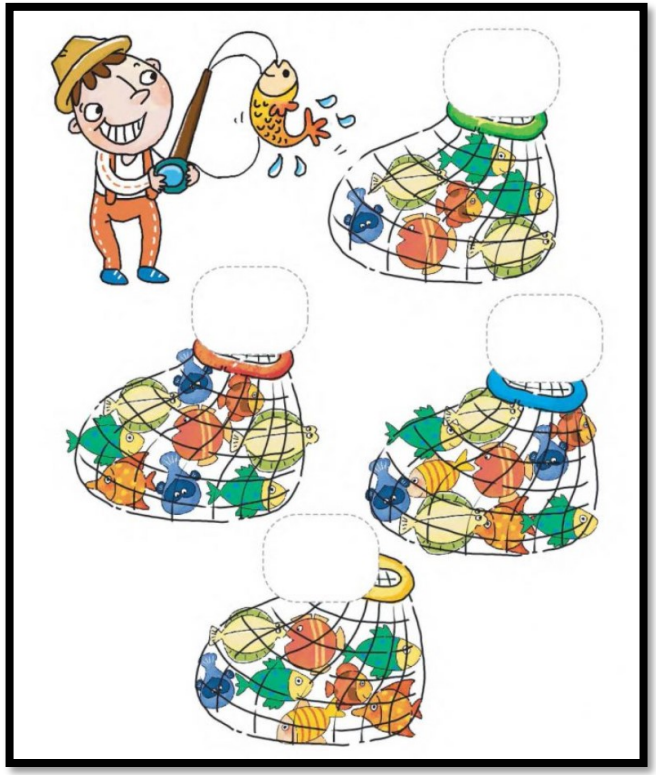

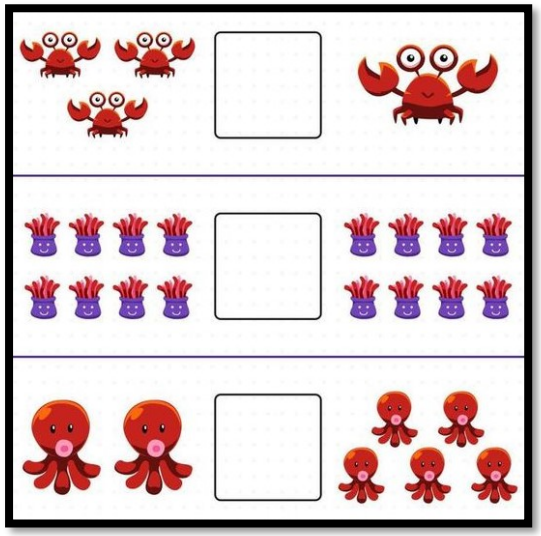

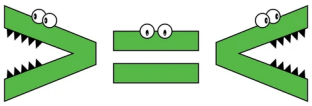

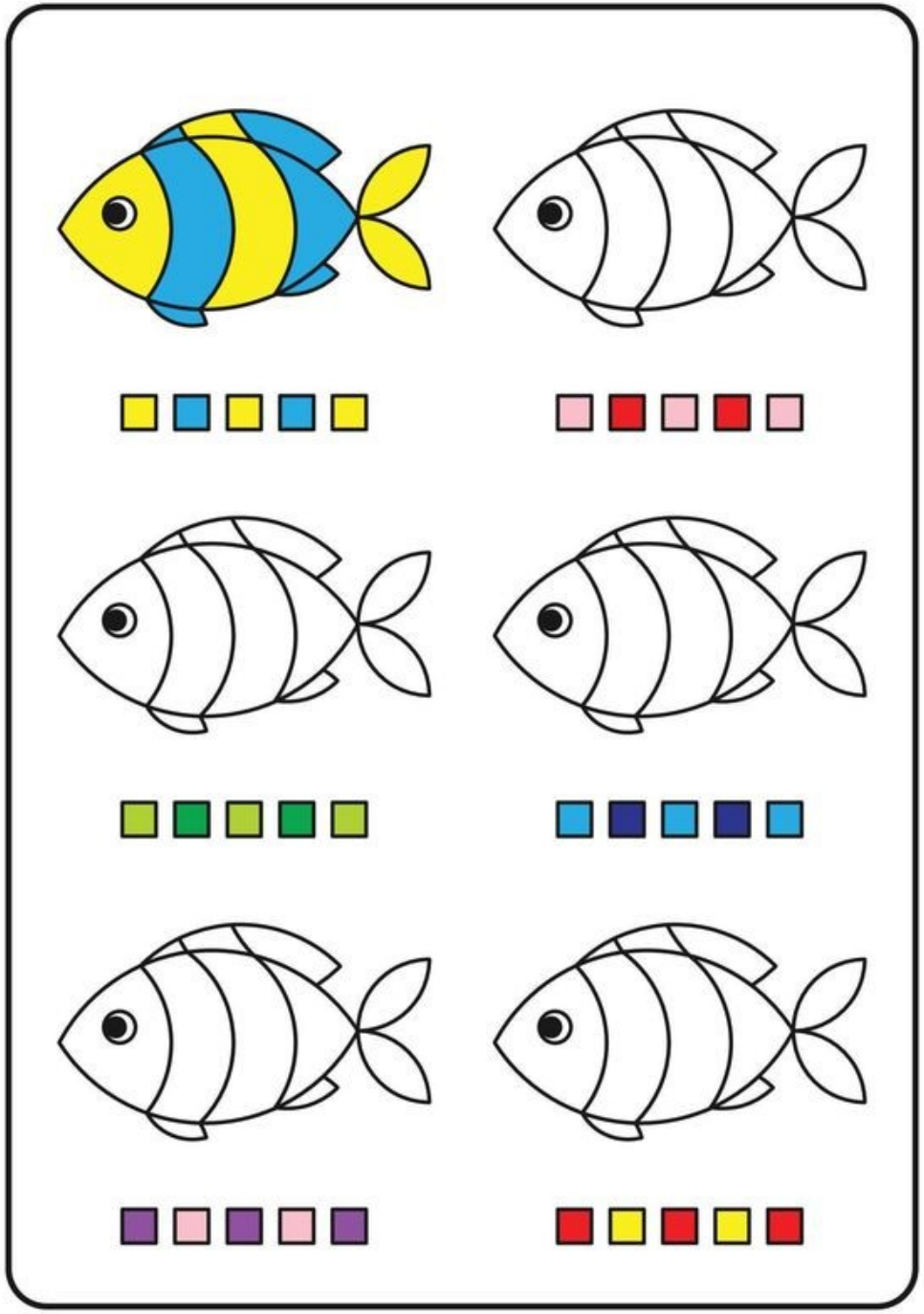

| | | |
|---|---|---|
| 4 | > | 3 |
| 4 | | 5 |
| 2 | | 2 |
| 5 | | 8 |
| 9 | | 6 |
| 1 | | 3 |
| 6 | | 6 |
| 7 | | 5 |
| 4 | | 2 |