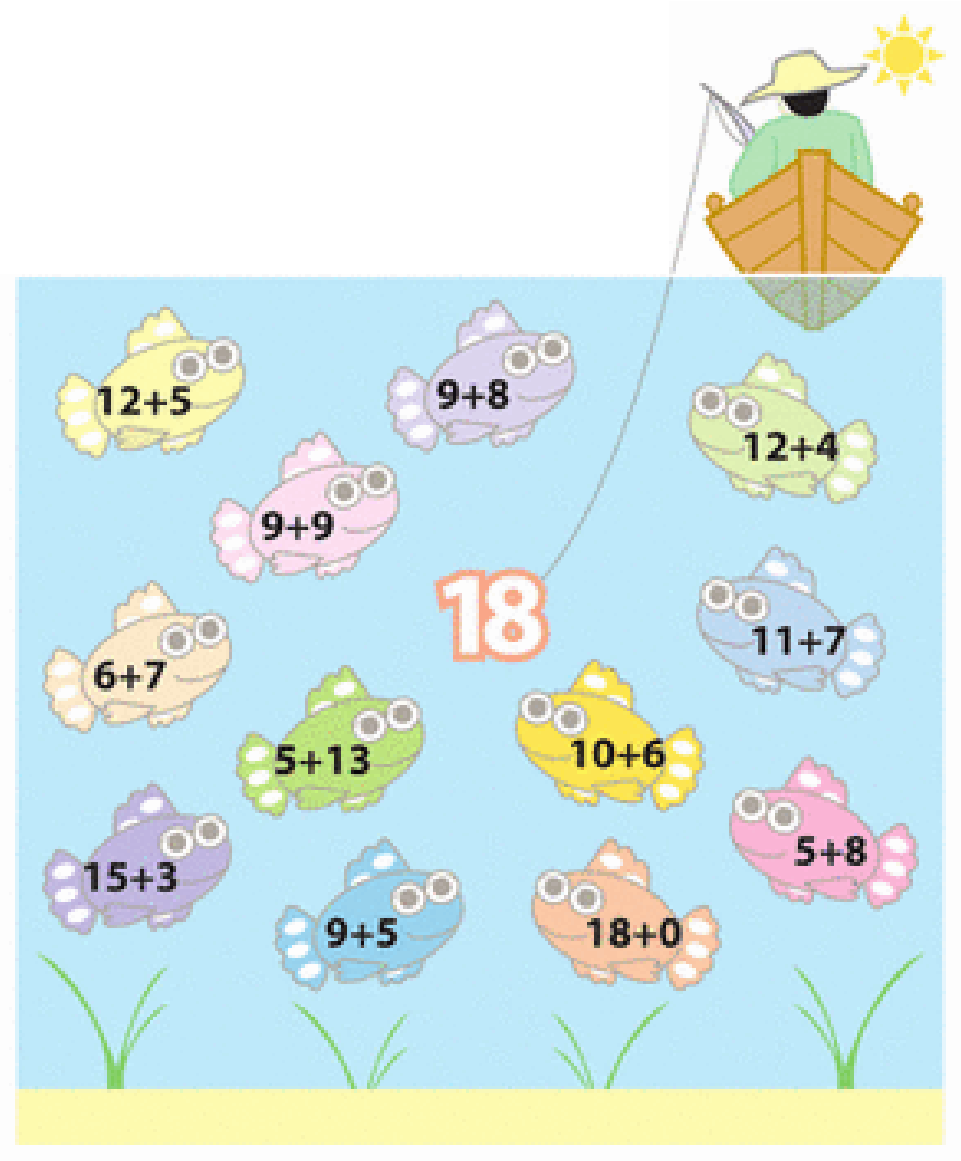

Veiddu alla fiska sem eru = 18

Stærðfræði

47

			2
	2		
	3		4
	1	2	

Nafn: _____

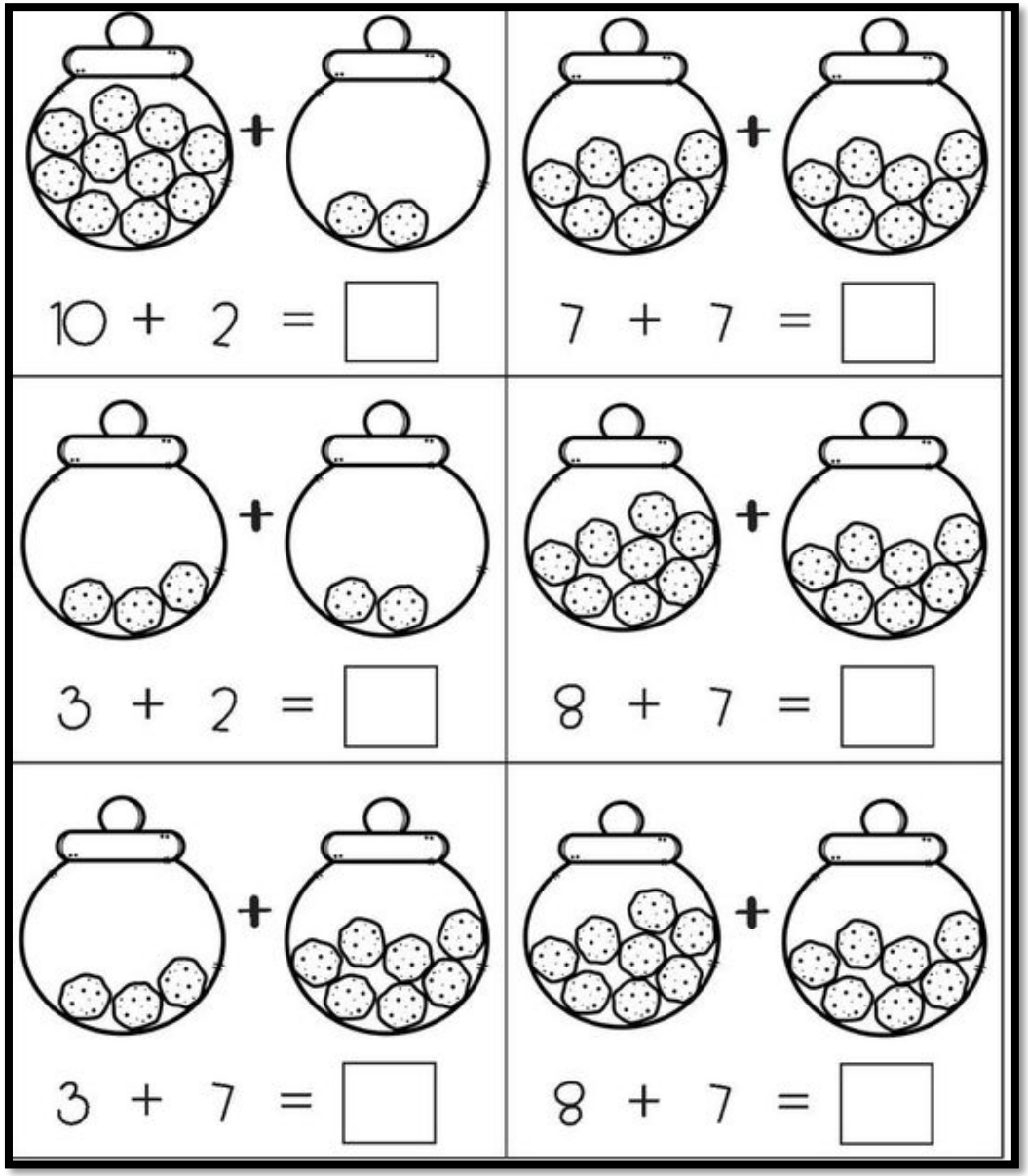
10 + 2 =
7 + 7 =
3 + 2 =
8 + 7 =
3 + 7 =
8 + 7 =

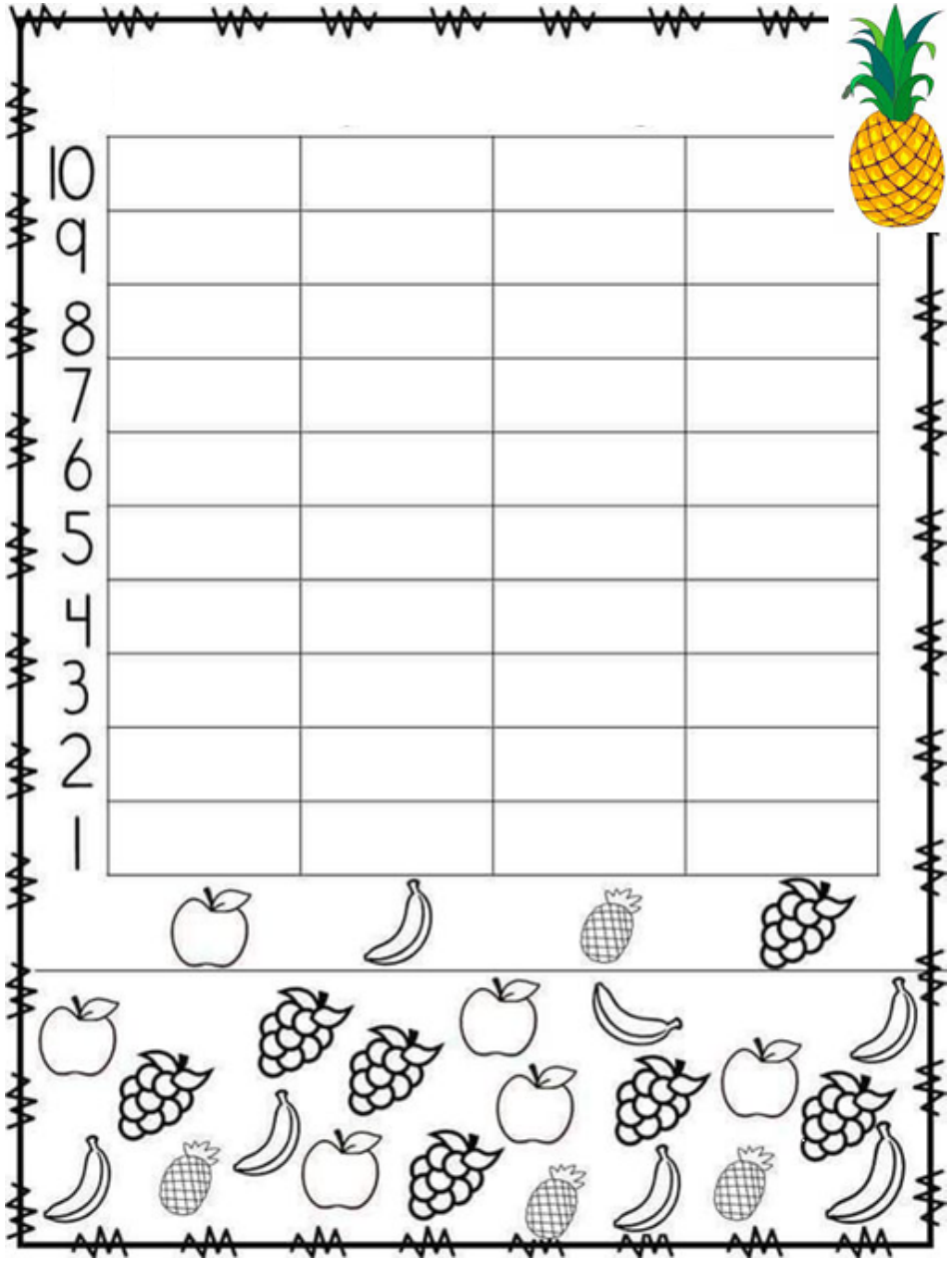
10
9
8
7
6
5
4
3
2
1

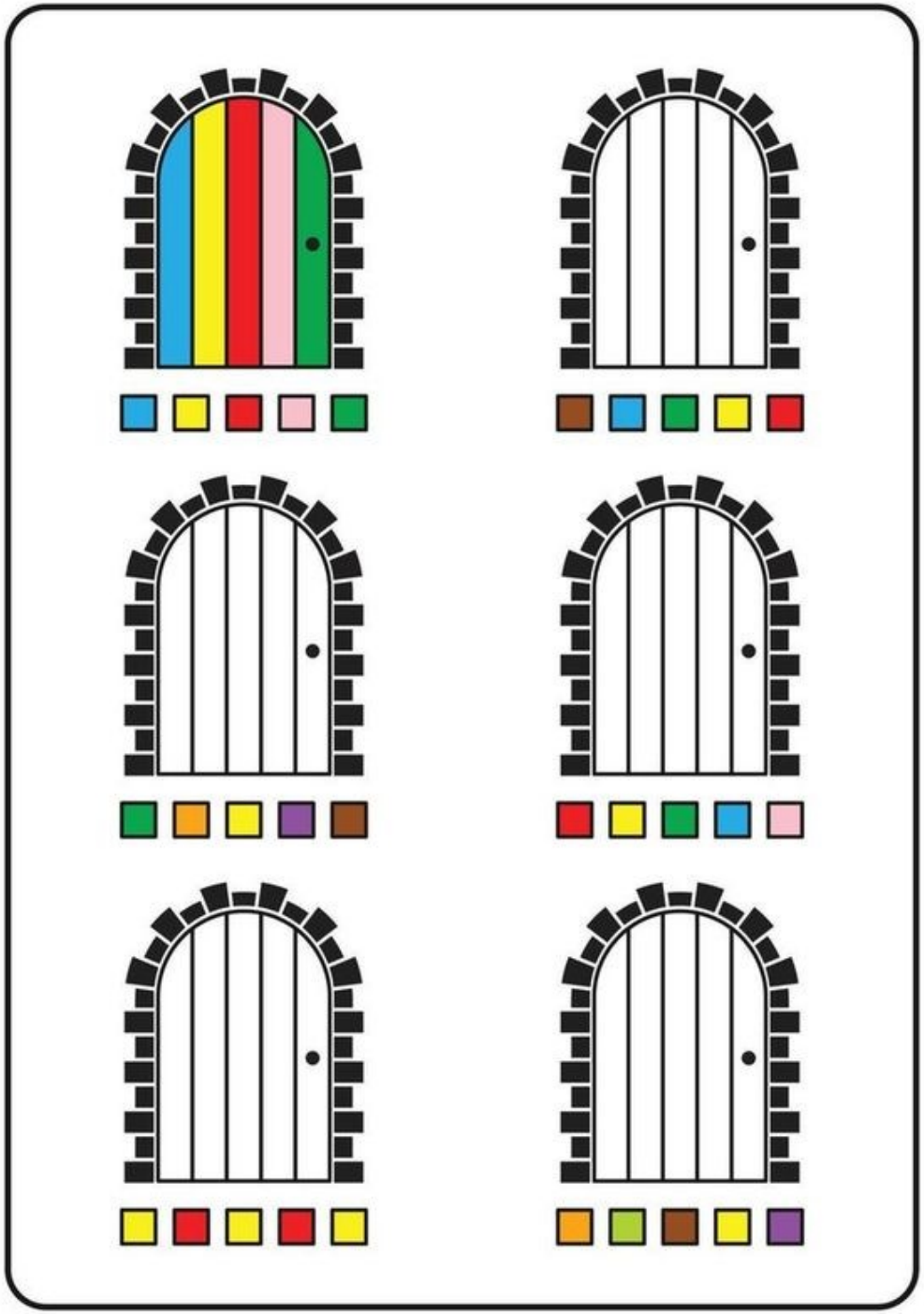

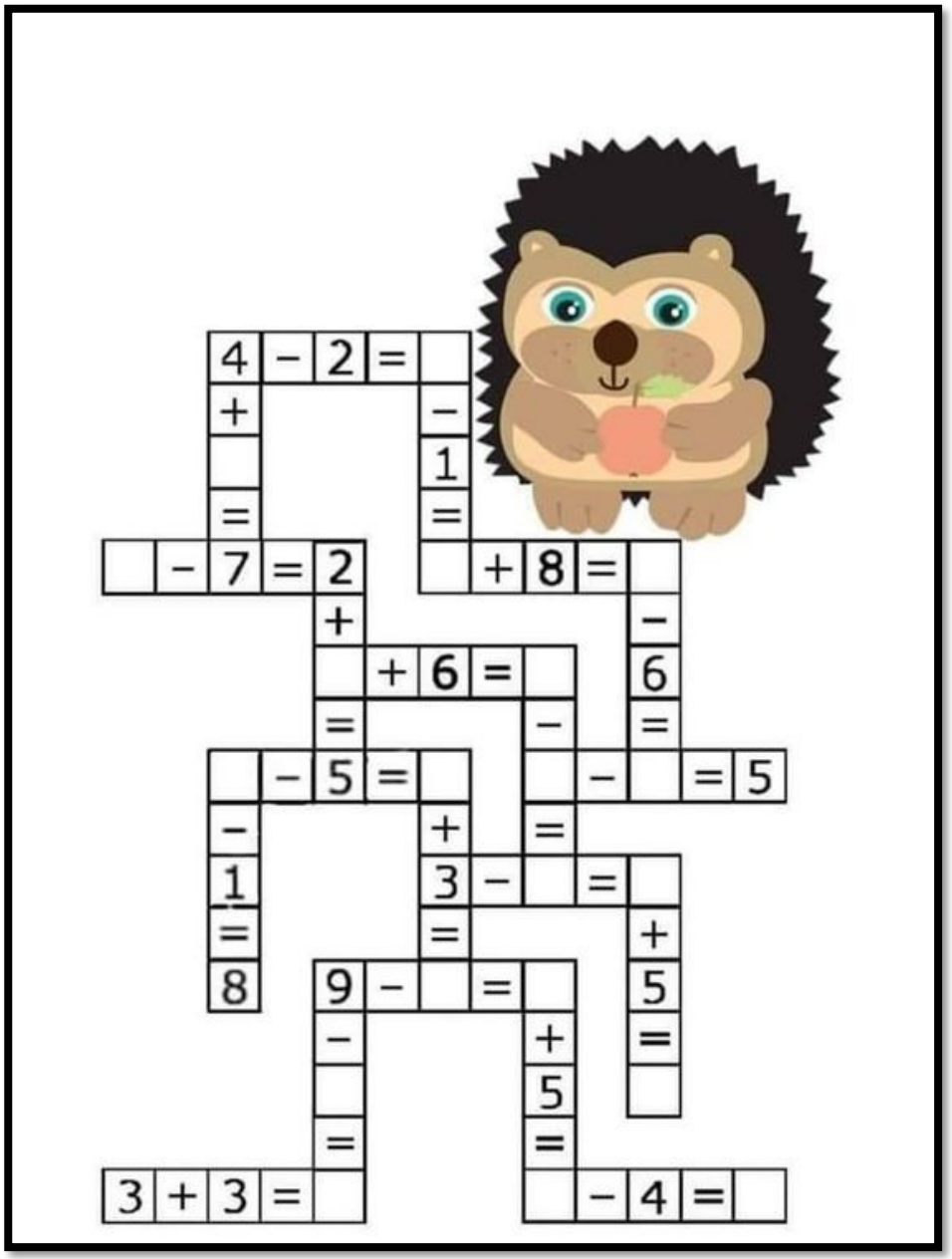
4 – 2 =
+ –
1
=
– 7 = 2 + 8 =
+ –
+ 6 = 6
= – =
– 5 = – = 5
– + =
1 3 – =
= = +
8 9 – = 5
– + =
5
= =
3 + 3 = – 4 =

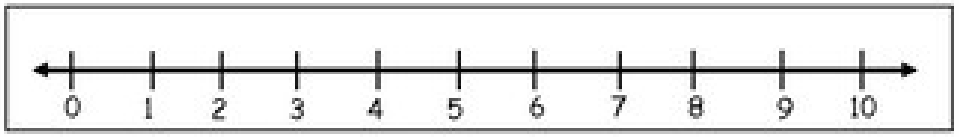

1	+
	3
	5
	7
	9
	11
	13
	15
	17
	19

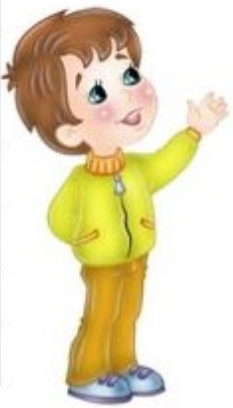

2	+
	2
	3
	4
	7
	8
	11
	12
	15
	18

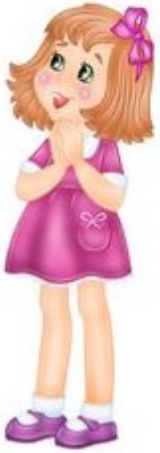

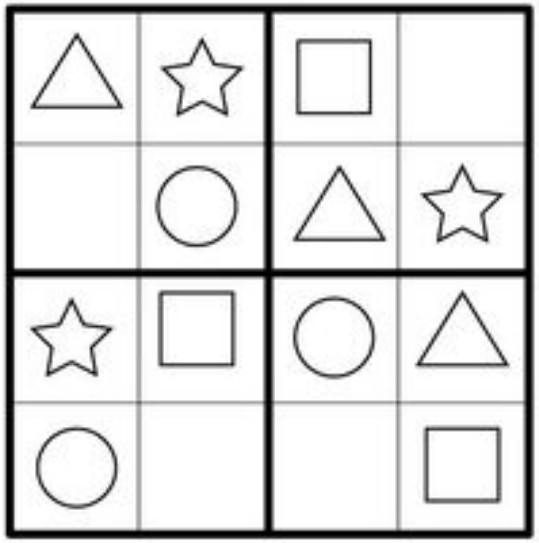

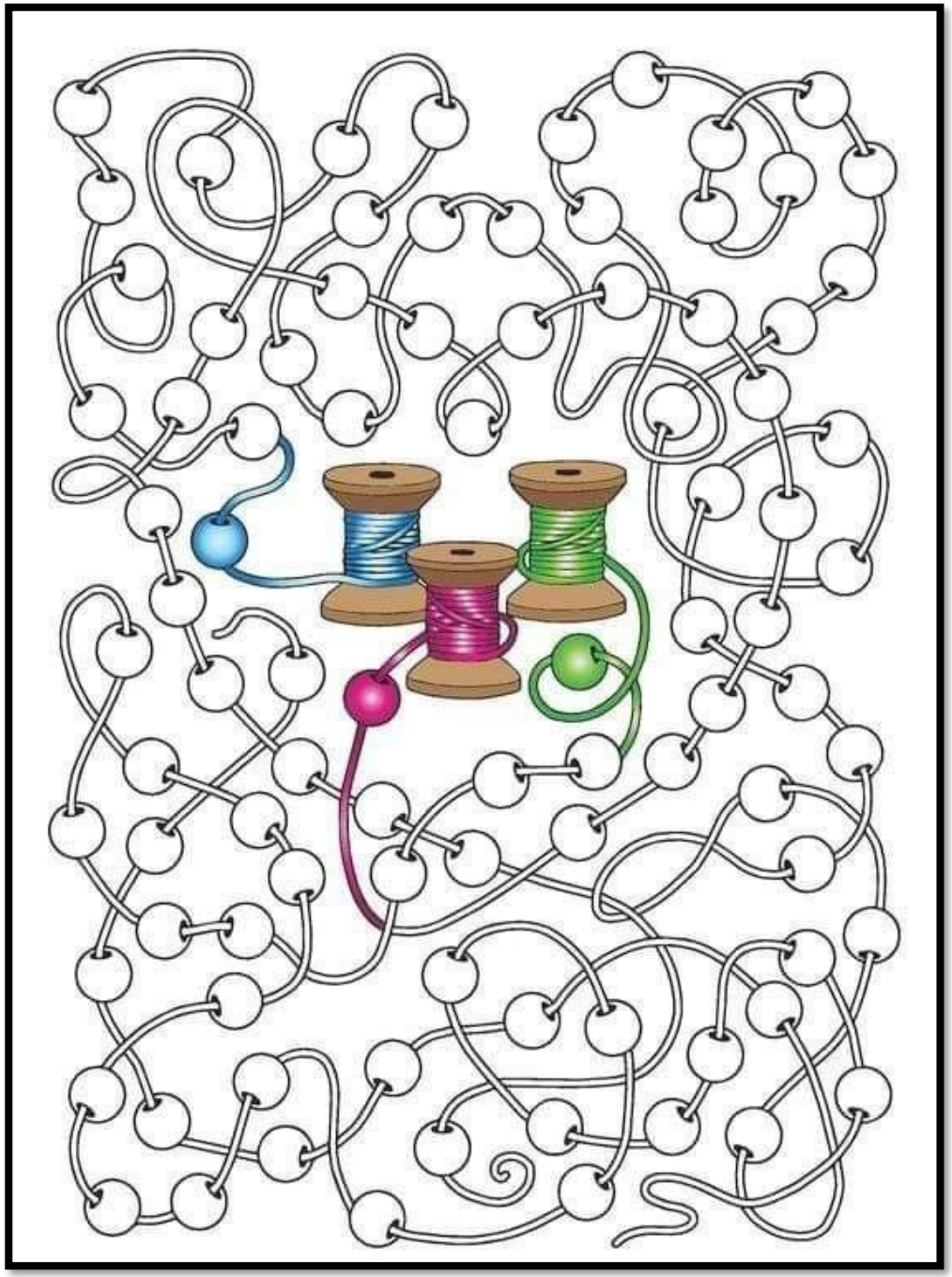

−	1
20	
18	
16	
14	
12	
10	
8	
6	
4	