Stærðfræði

58

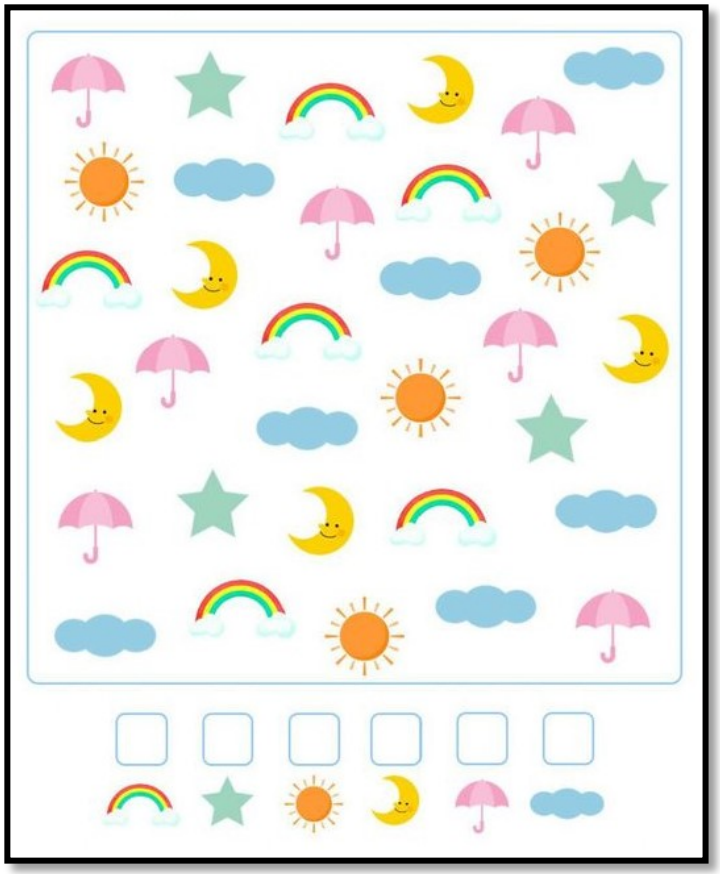

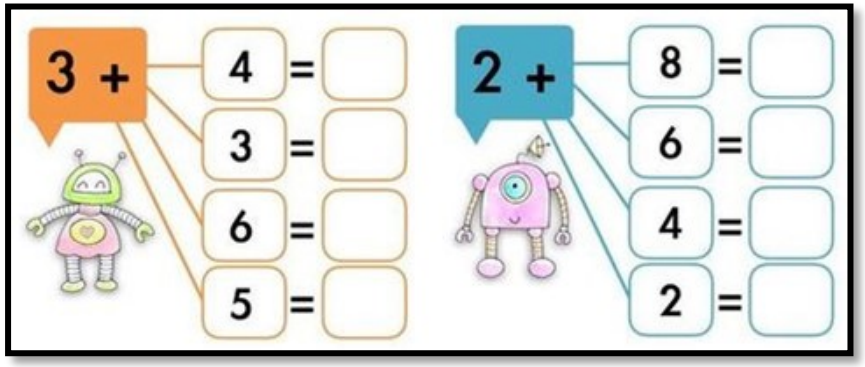


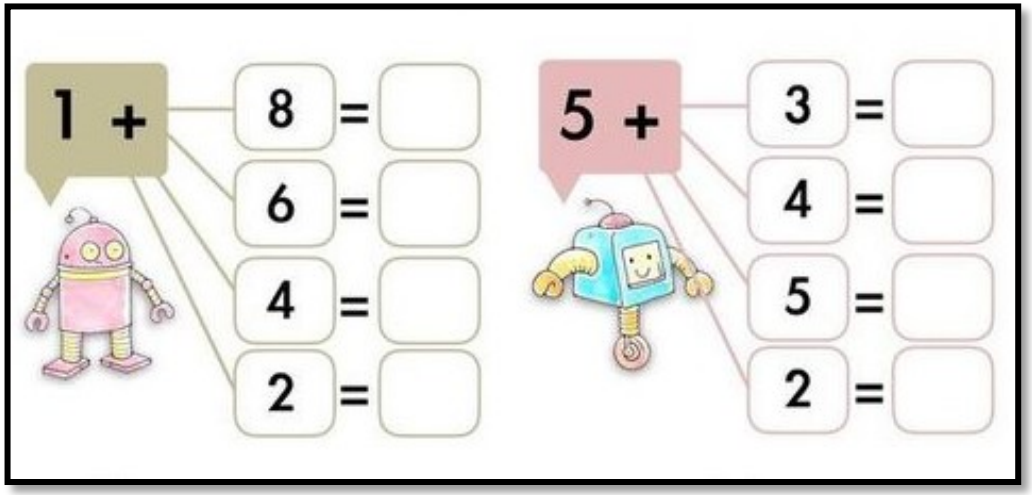


Nafn: _____

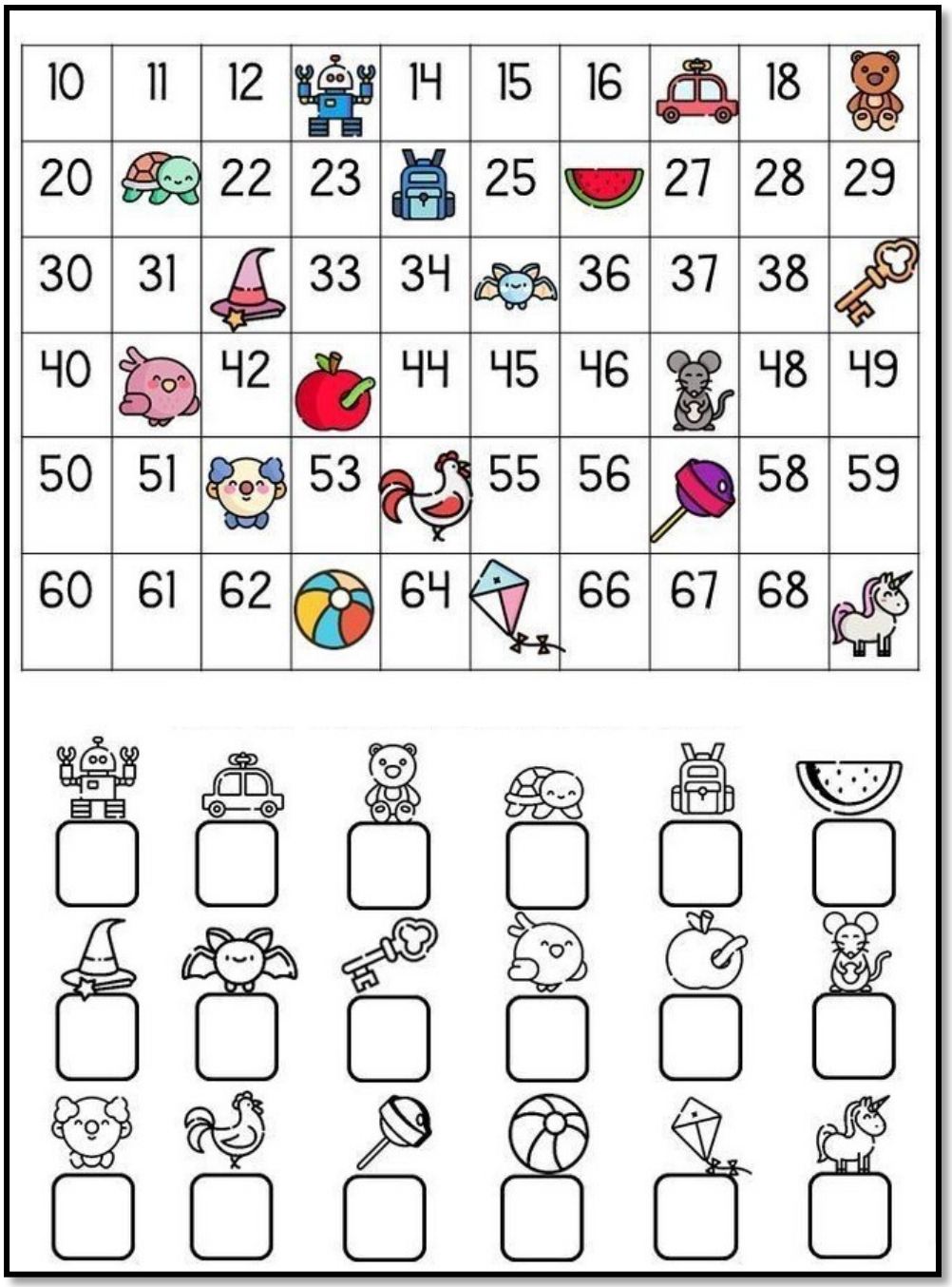

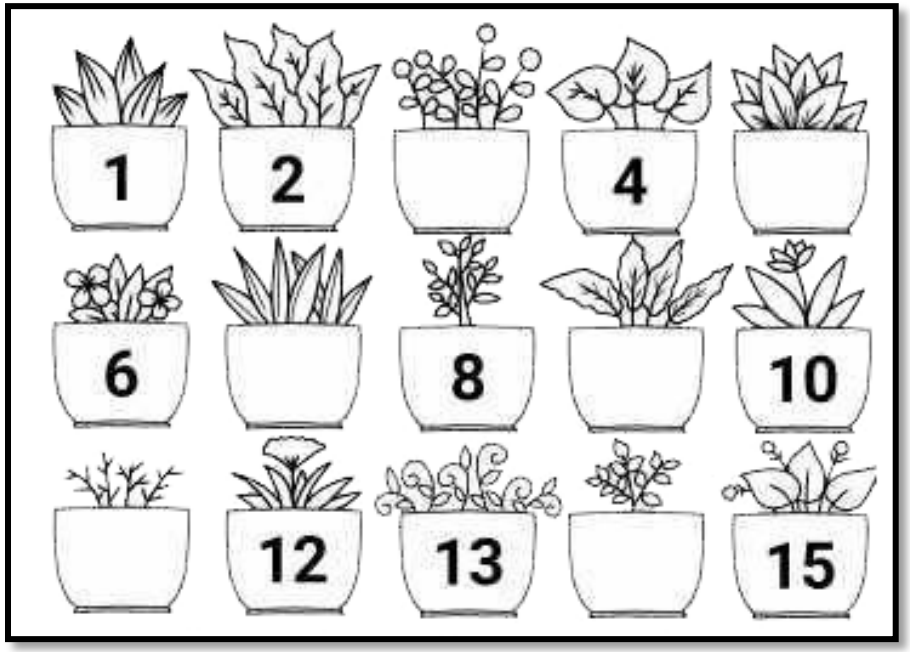

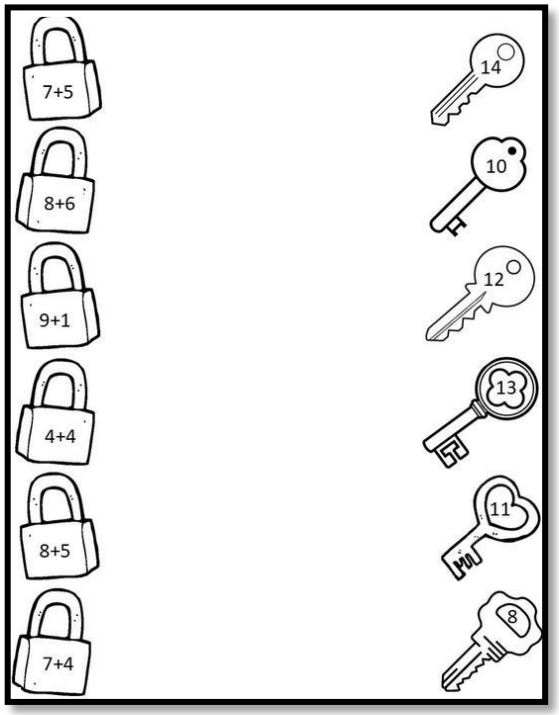

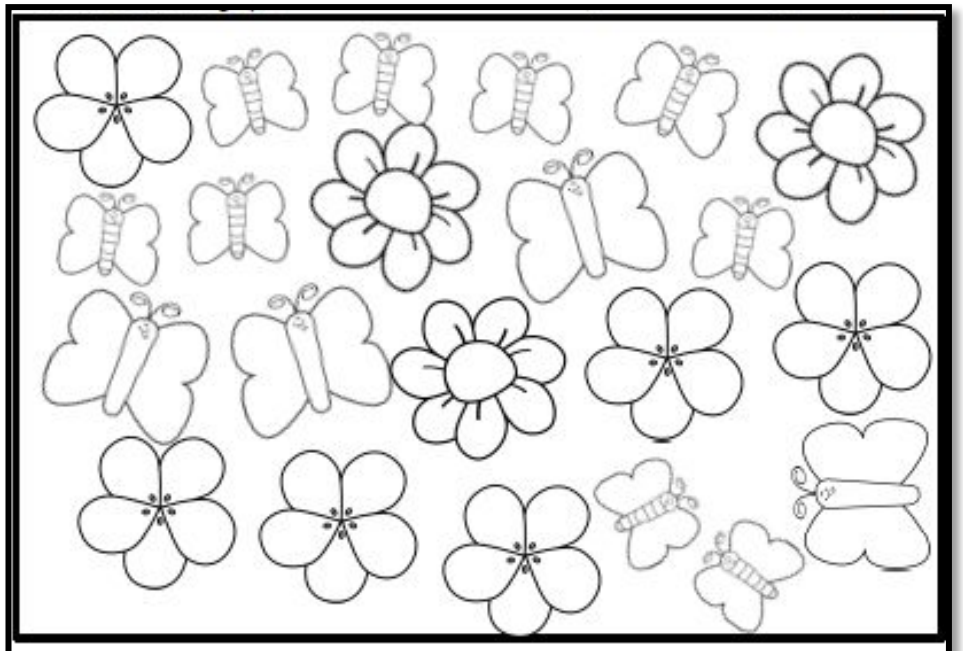

| | | | | | | | | | |
|---|---|---|---|---|---|---|---|---|---|
| 10 | 11 | 12 | | 14 | 15 | 16 | | 18 | |
| 20 | | 22 | 23 | | 25 | | 27 | 28 | 29 |
| 30 | 31 | | 33 | 34 | | 36 | 37 | 38 | |
| 40 | | 42 | | 44 | 45 | 46 | | 48 | 49 |
| 50 | 51 | | 53 | | 55 | 56 | | 58 | 59 |
| 60 | 61 | 62 | | 64 | | 66 | 67 | 68 | |

| | 1 | 2 | 3 | 4 | 5 | 6 | 7 | 8 | 9 | 10 | 11 | 12 |
|---|---|---|---|---|---|---|---|---|---|---|---|---|
| | | | | | | | | | | | | |
| | | | | | | | | | | | | |
| | | | | | | | | | | | | |
| | | | | | | | | | | | | |

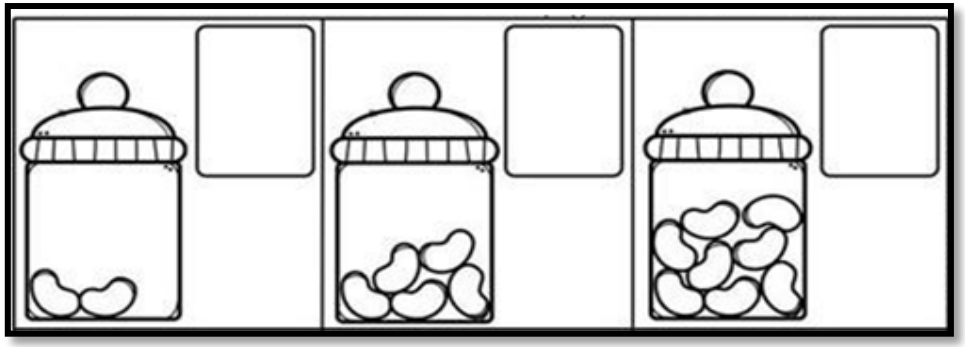

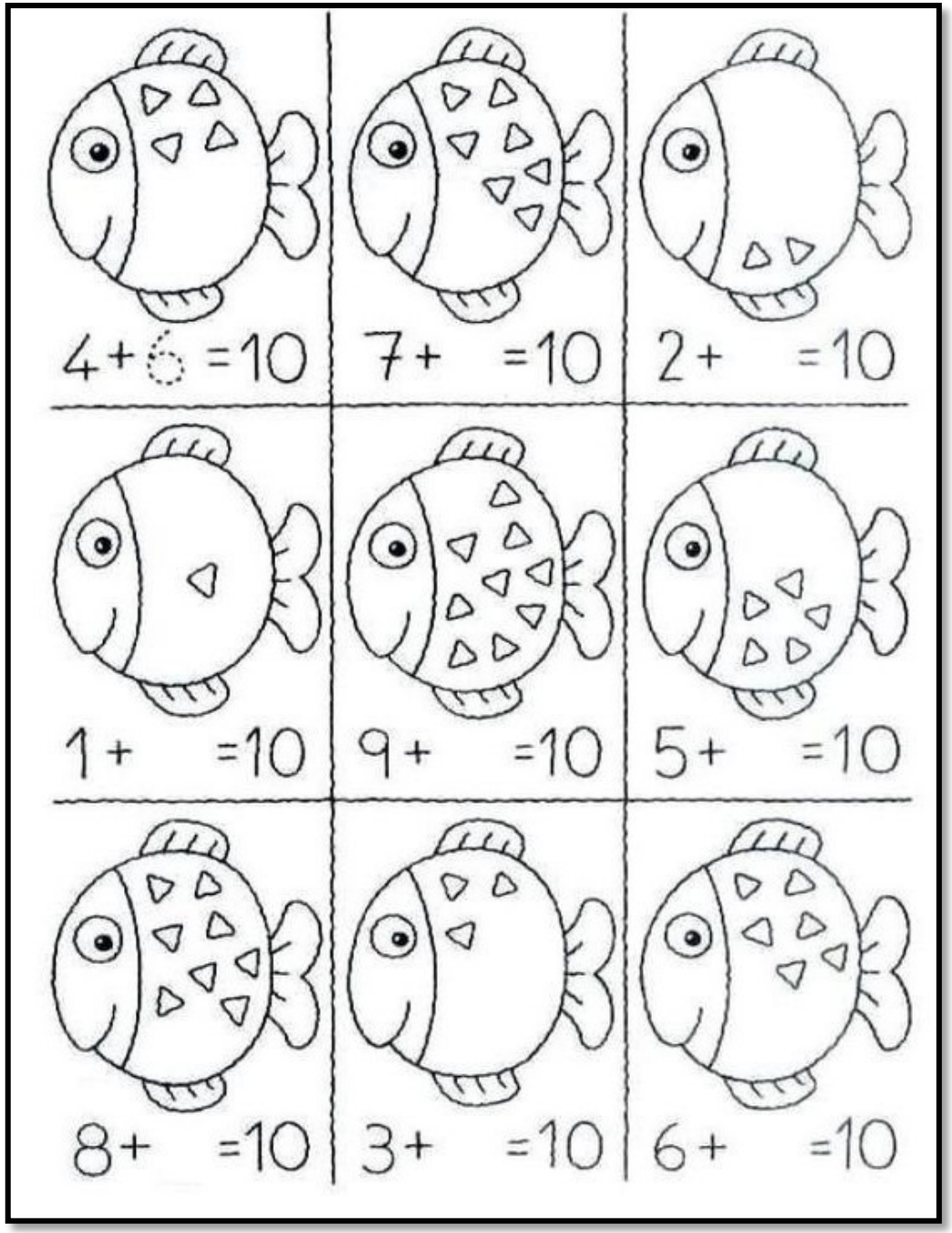

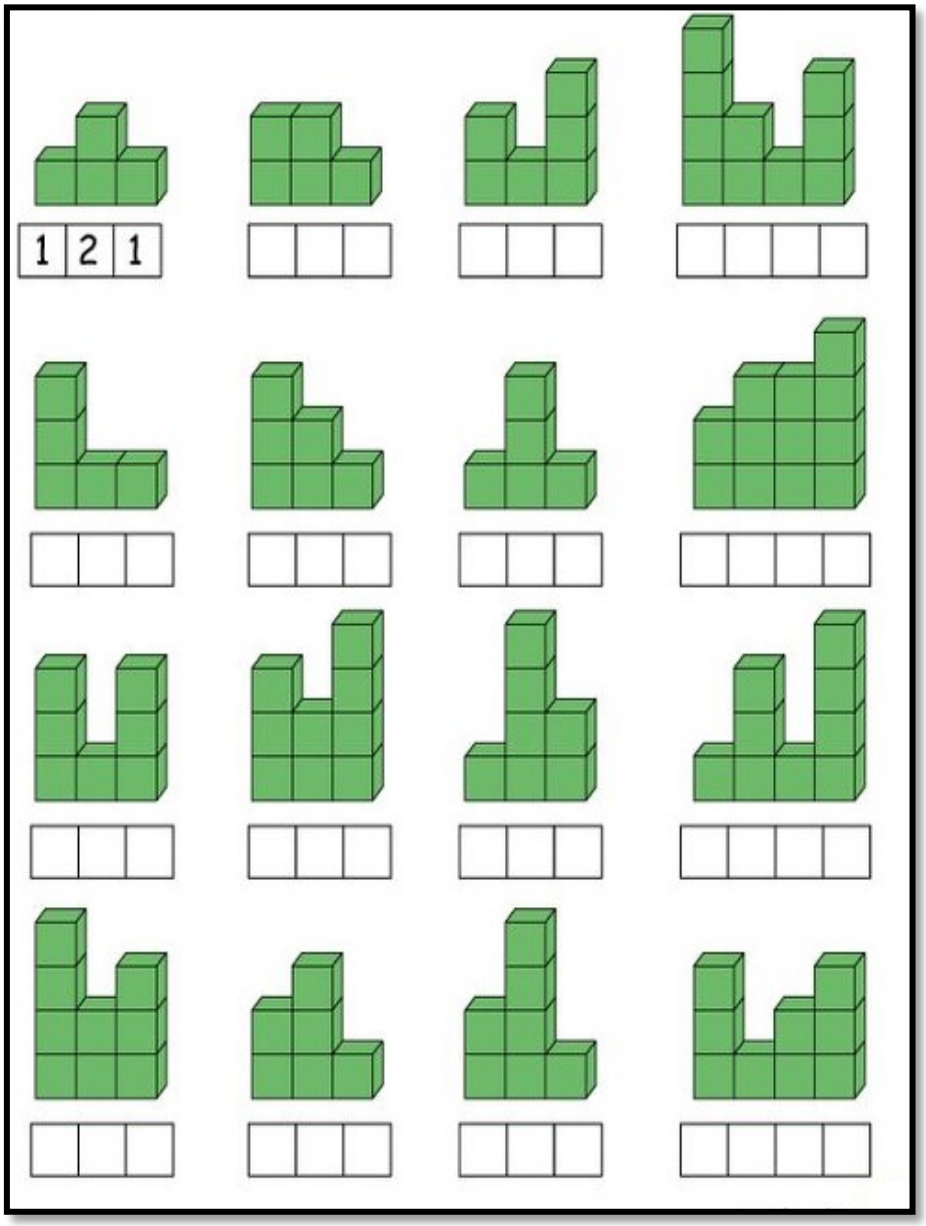
1 2 1

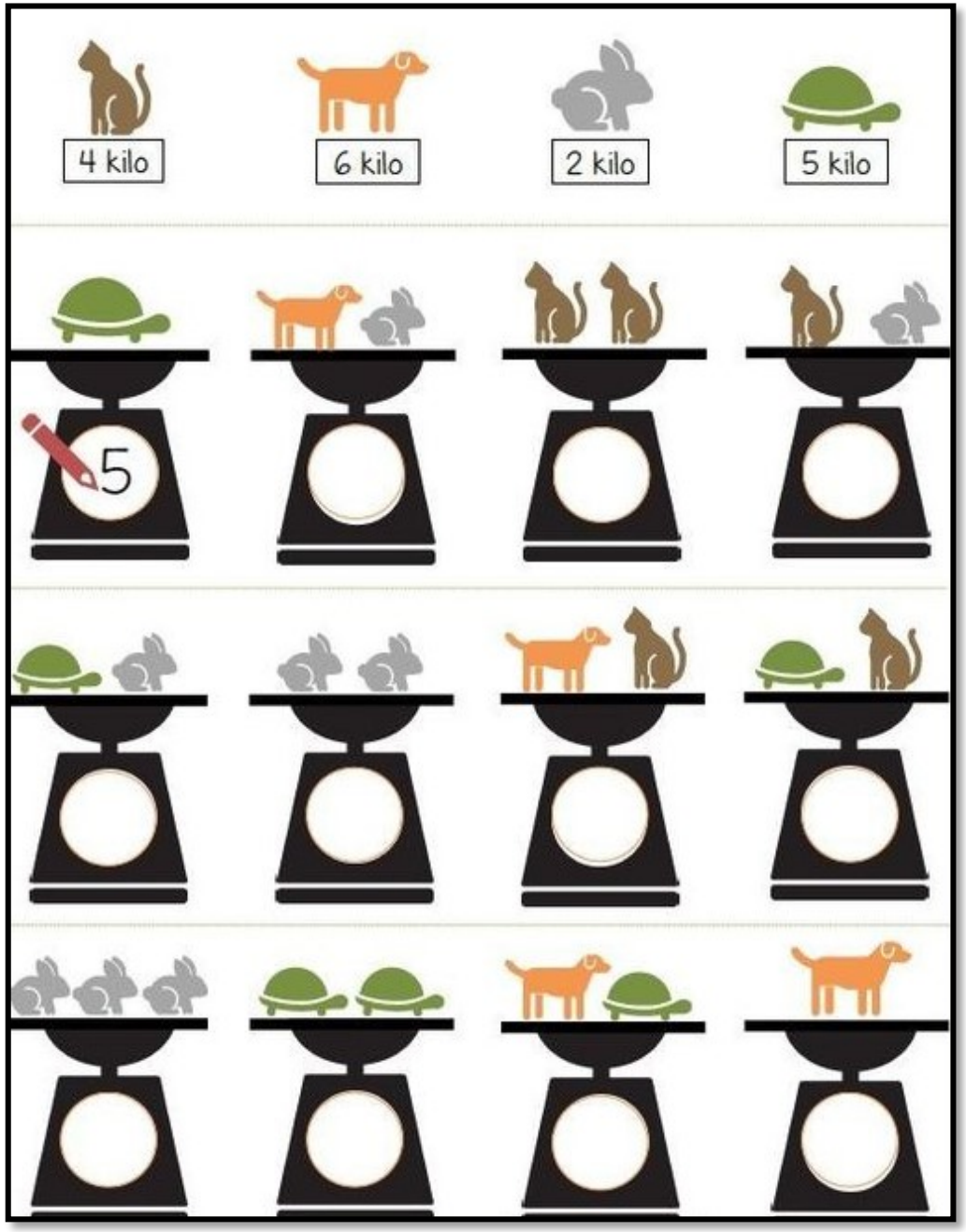
4 kilo
6 kilo
2 kilo
5 kilo
5