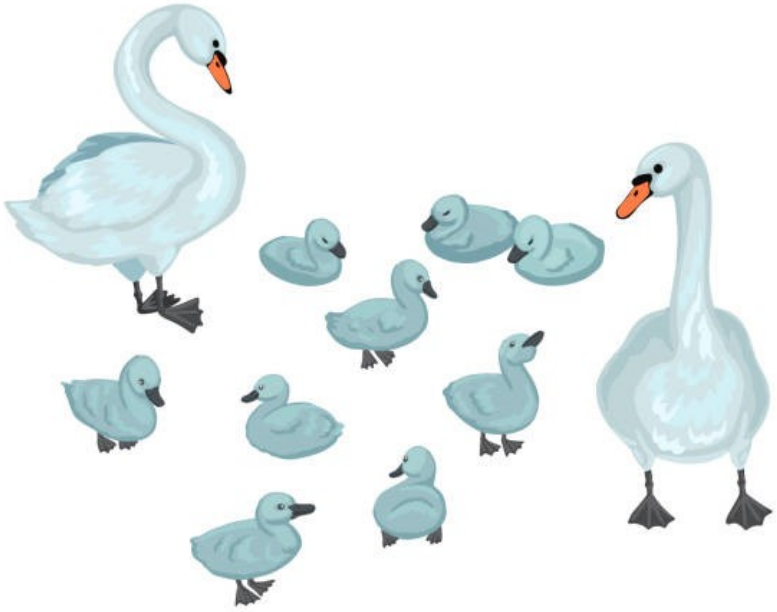

Hvað eru fuglarnir margir ? _____

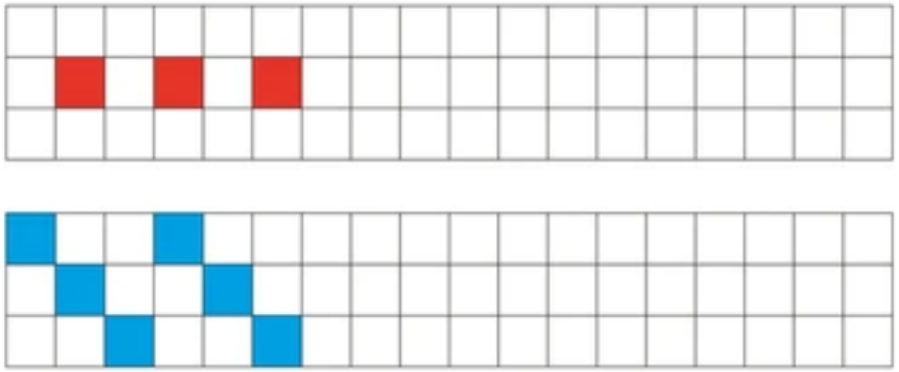

Haltu áfram með mynstrið

Stærðfræði

13

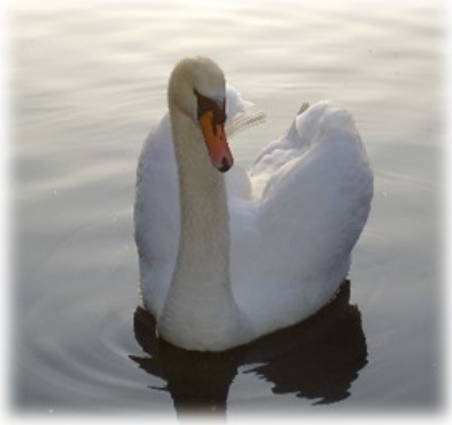

Nafn: _____

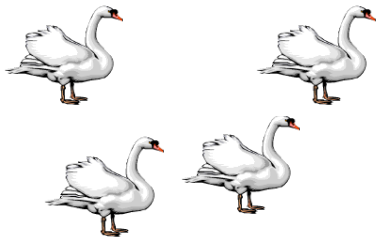

1 2 3 4 5 6 7 8

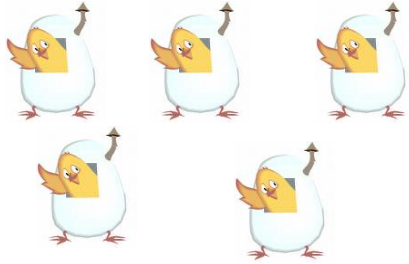

1 2 3 4 5 6 7 8

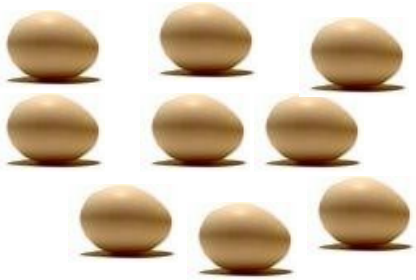

1 2 3 4 5 6 7 8 9

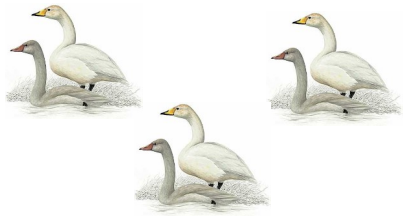

1 2 3 4 5 6 7 8

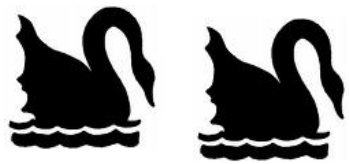

1 2 3 4 5 6 7 8

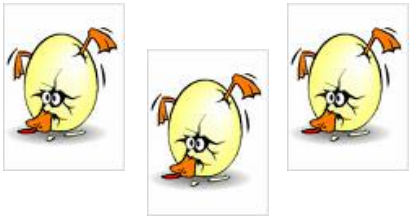

1 2 3 4 5 6 7 8

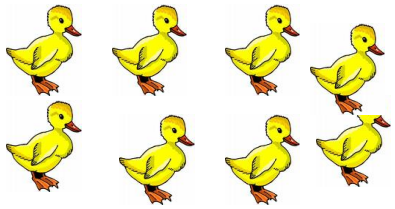

1 2 3 4 5 6 7 8

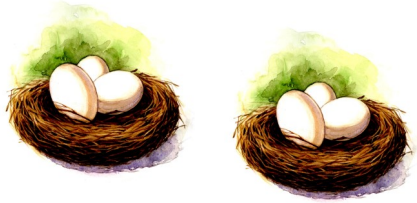

1 2 3 4 5 6 7 8 9

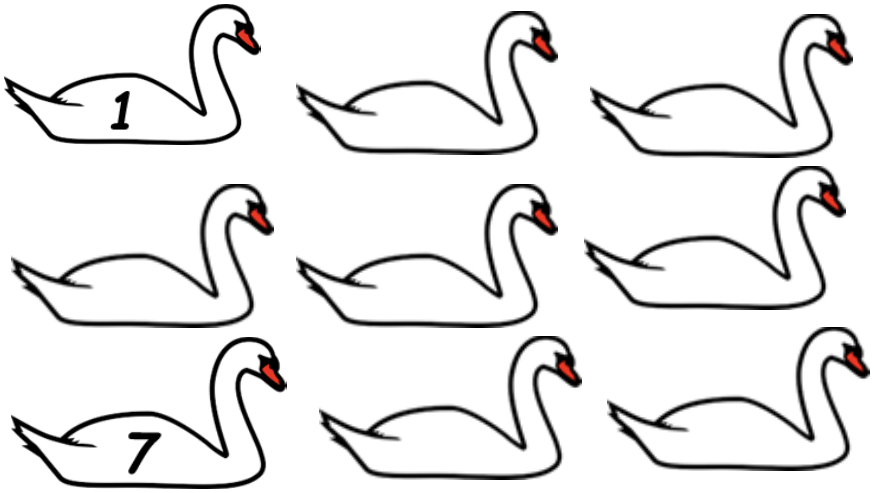

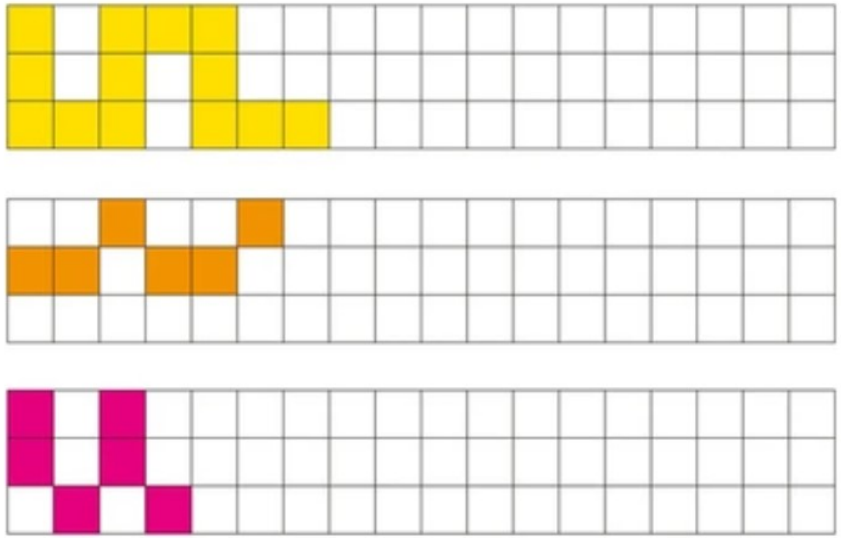

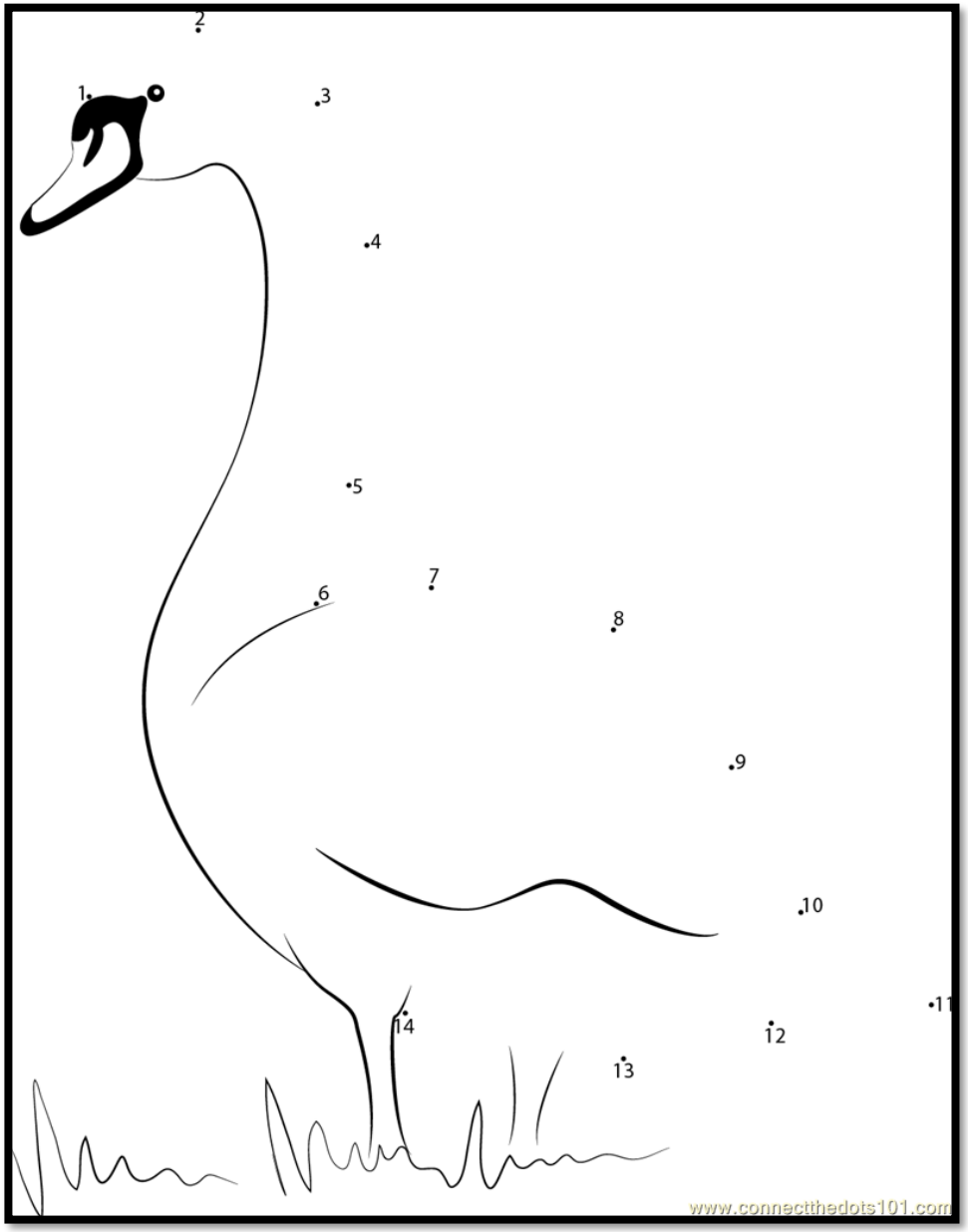

Hvaða tölur vantar ?

1
2
3
4
5
6
7
8
9
10
11
12
13
14
www.connectthedots101.com

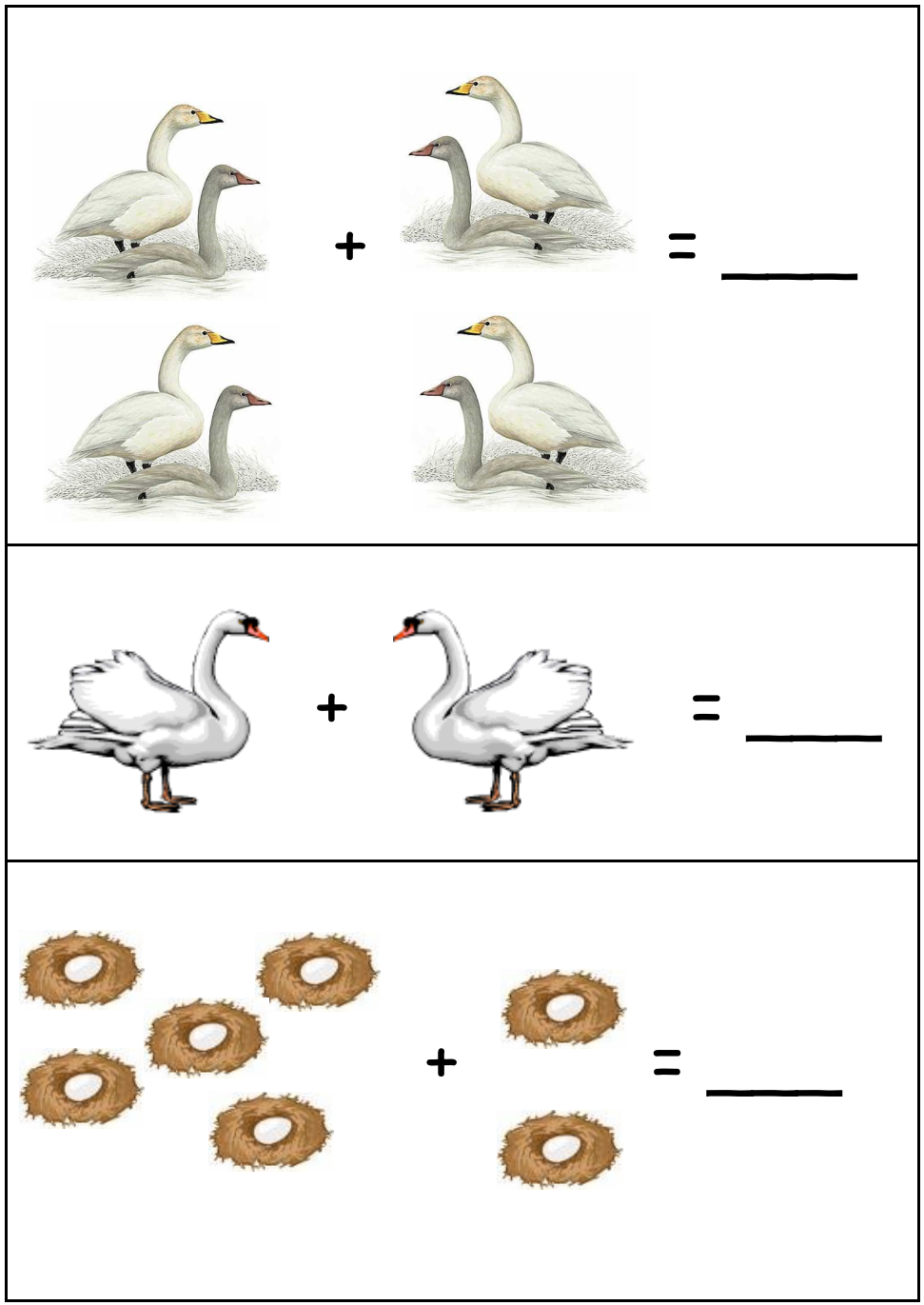
+
=
+
=
+
=

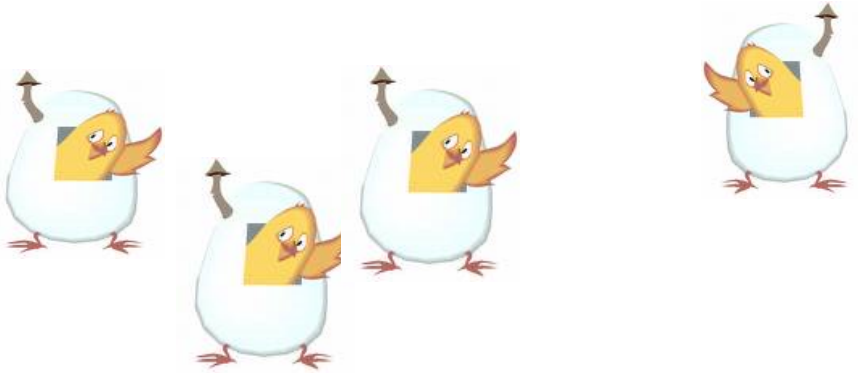

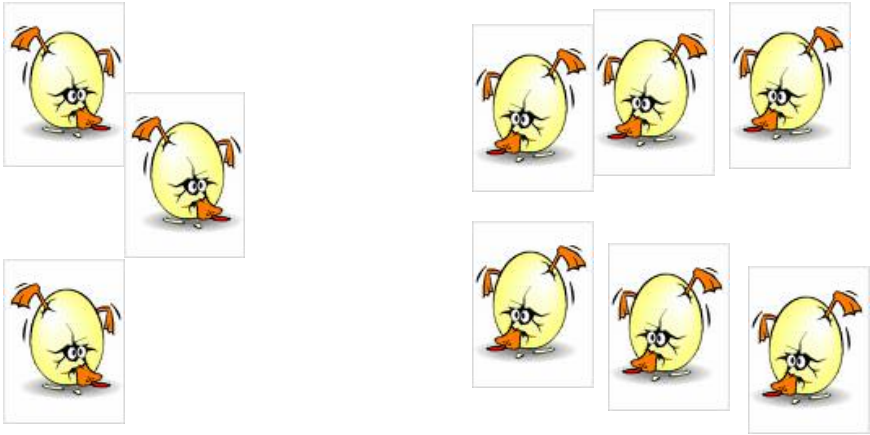

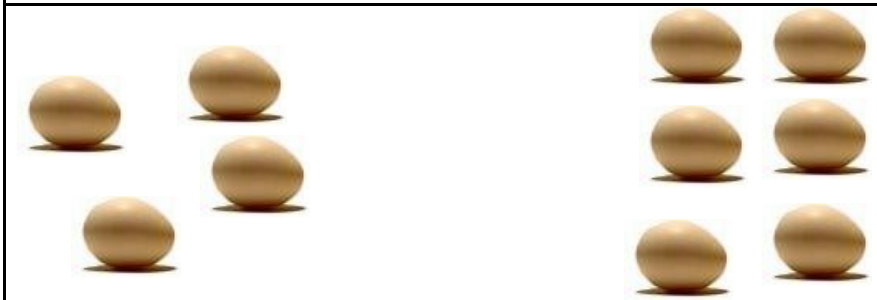

Settu ◯ utan um þá sem eru **færri**

Settu ◯ utan um **stærri** töluna	
3	6
10	7
8	5
4	2
5	10
7	5
4	9
1	5