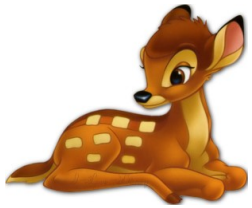

1 2 3 4 5 6 7 8

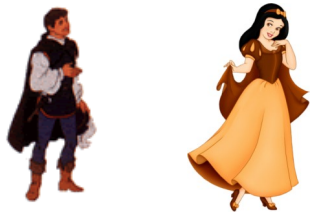

1 2 3 4 5 6 7 8

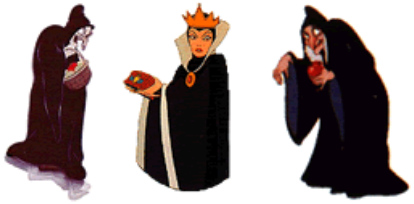

1 2 3 4 5 6 7 8

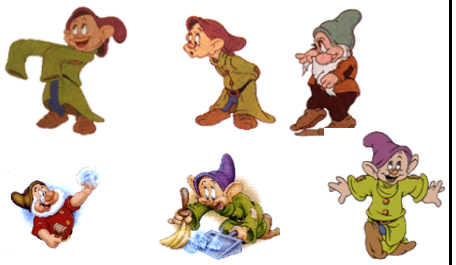

1 2 3 4 5 6 7 8

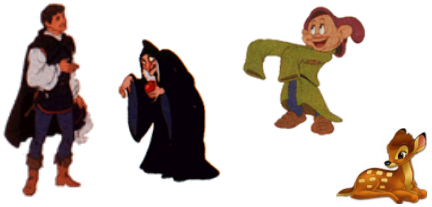

1 2 3 4 5 6 7 8

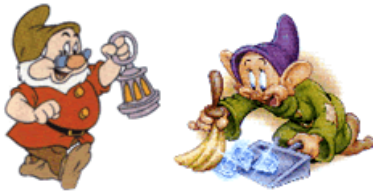

1 2 3 4 5 6 7 8

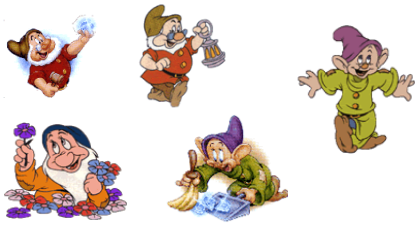

1 2 3 4 5 6 7 8

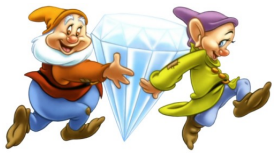

1 2 3 4 5 6 7 8

Stærðfræði

5

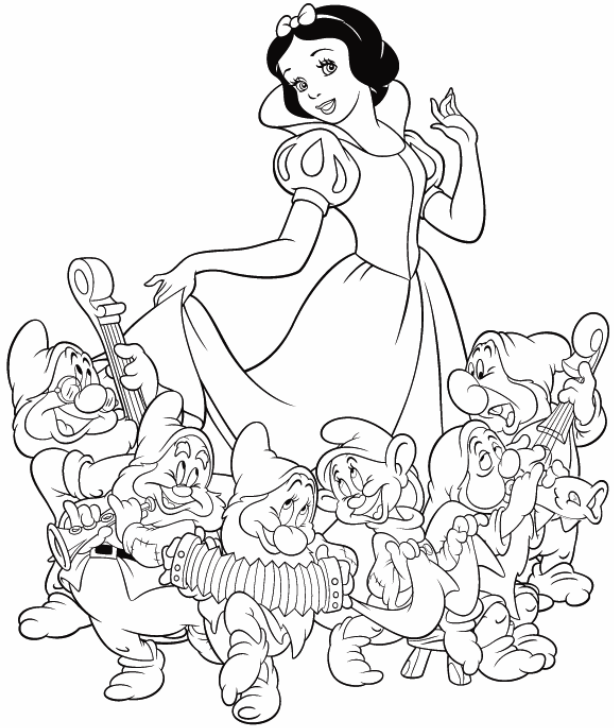

Nafn: _____

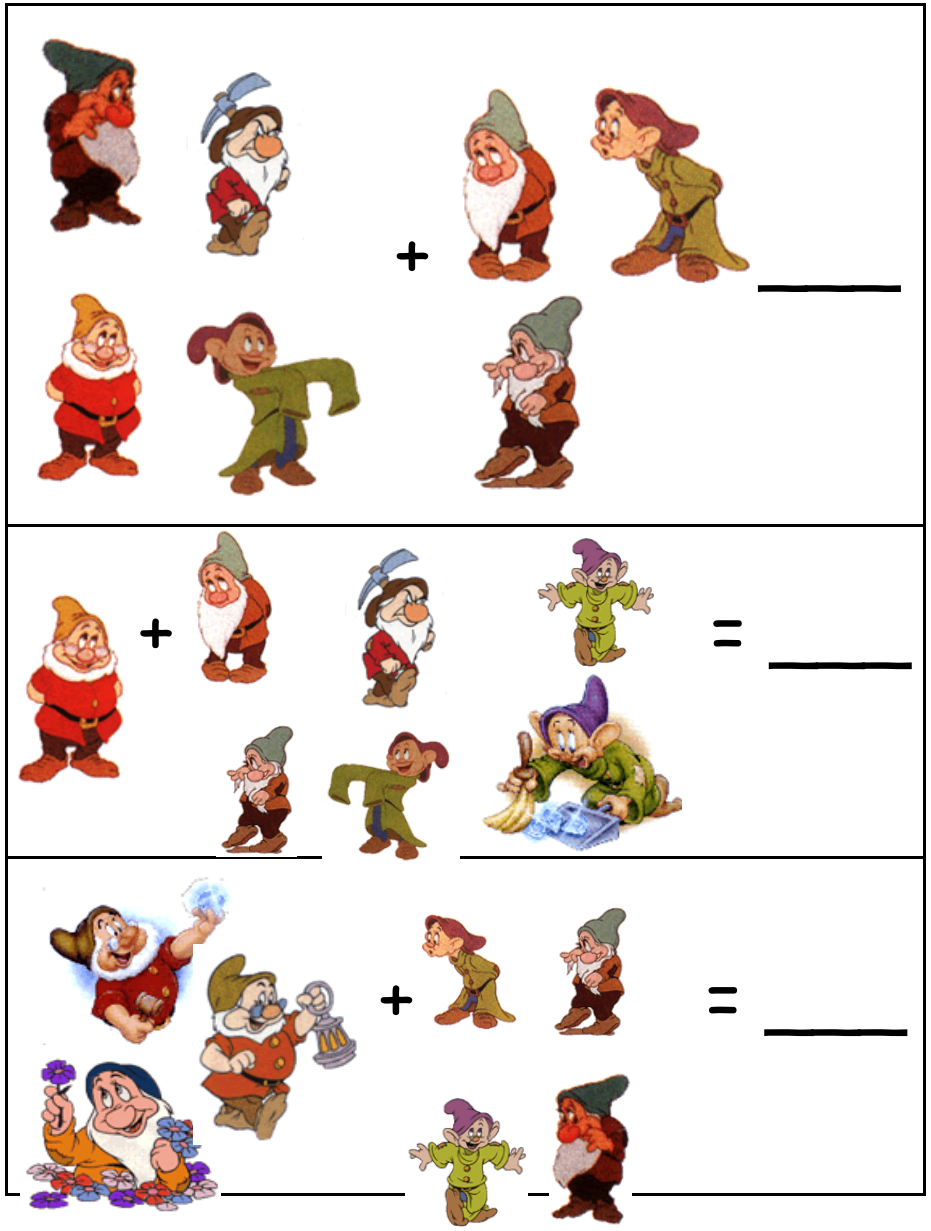

Teiknaðu 6

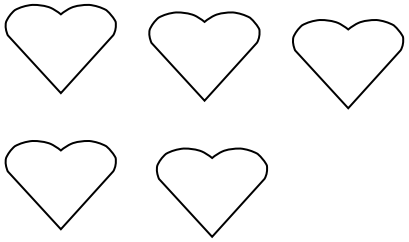

Teiknaðu 4

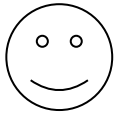

Teiknaðu 10

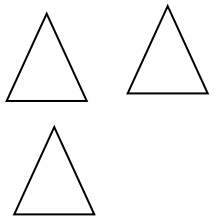

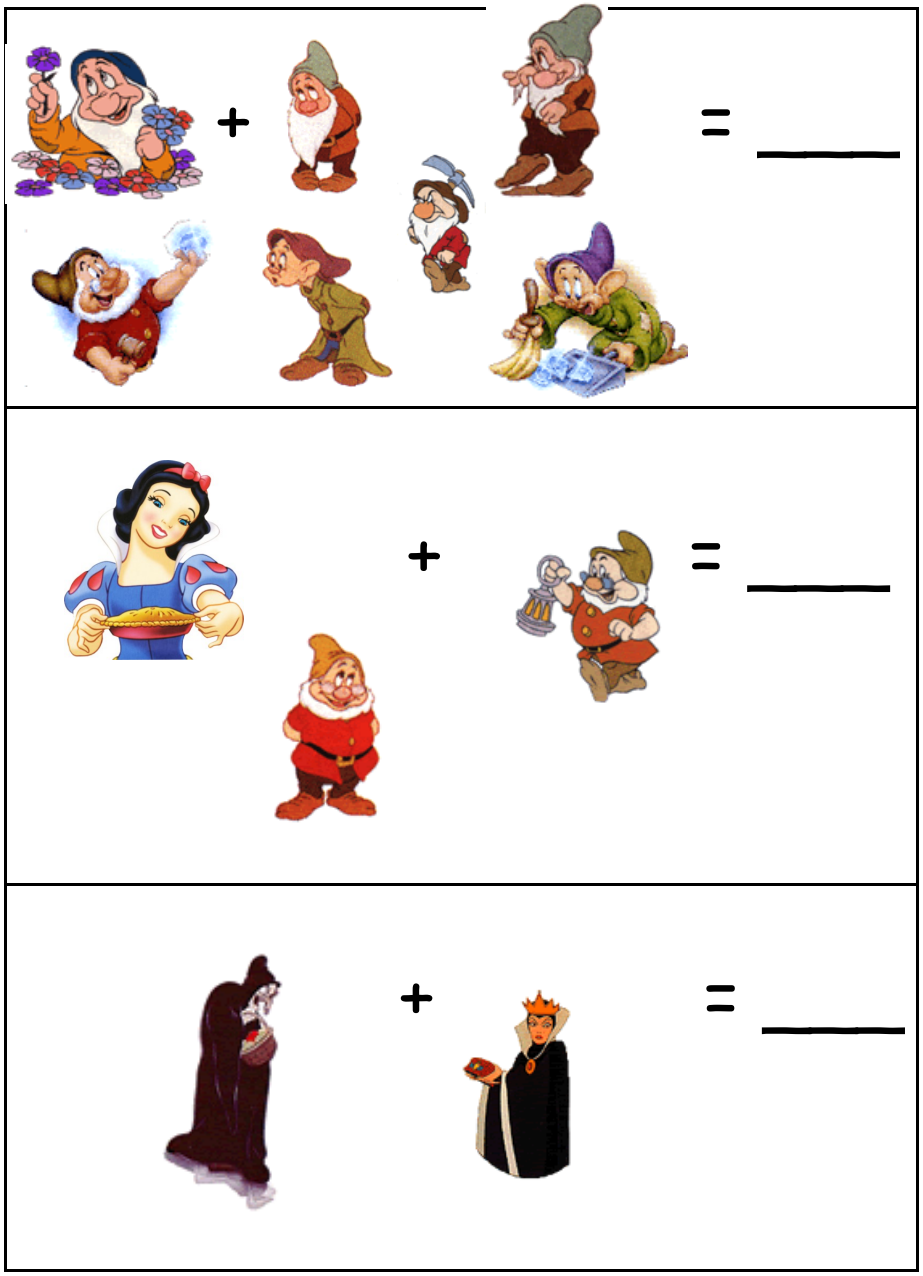

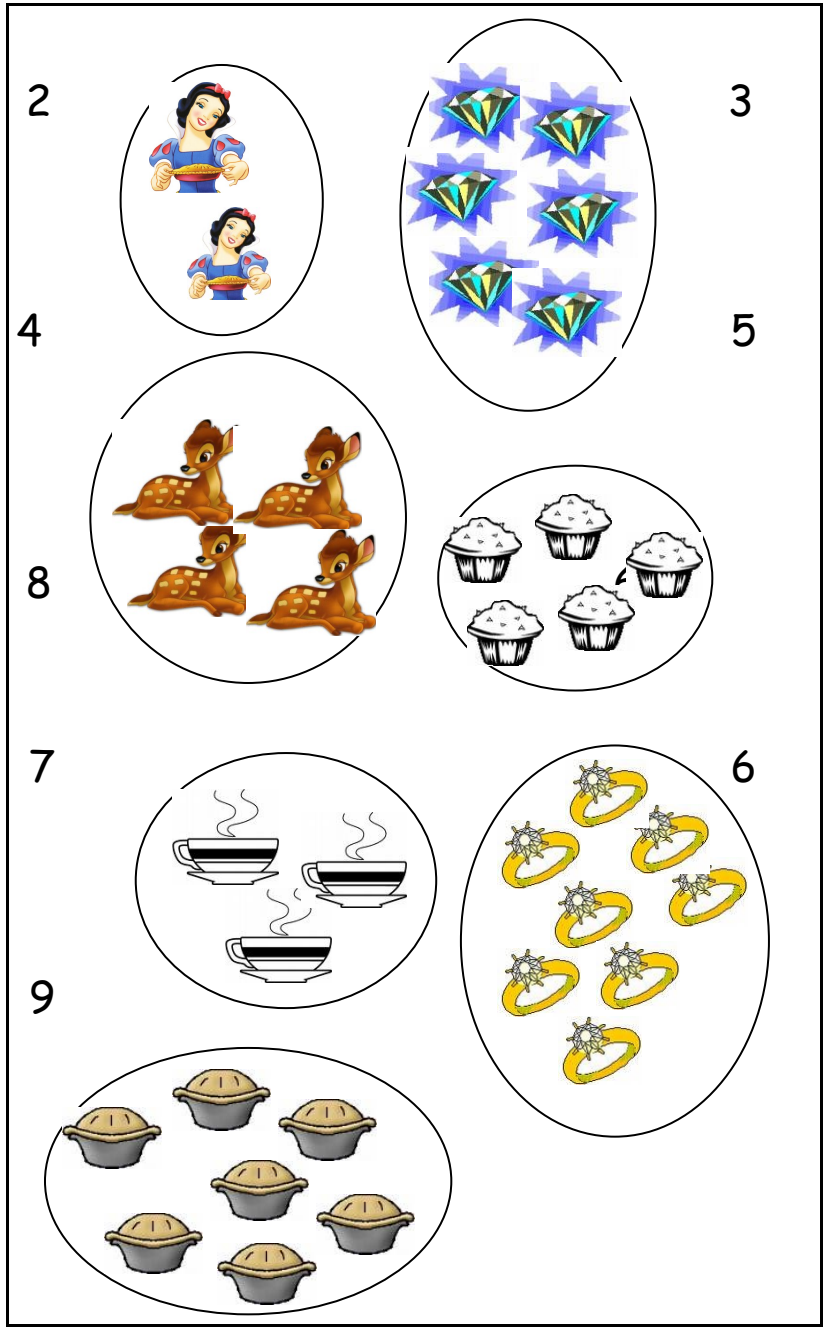

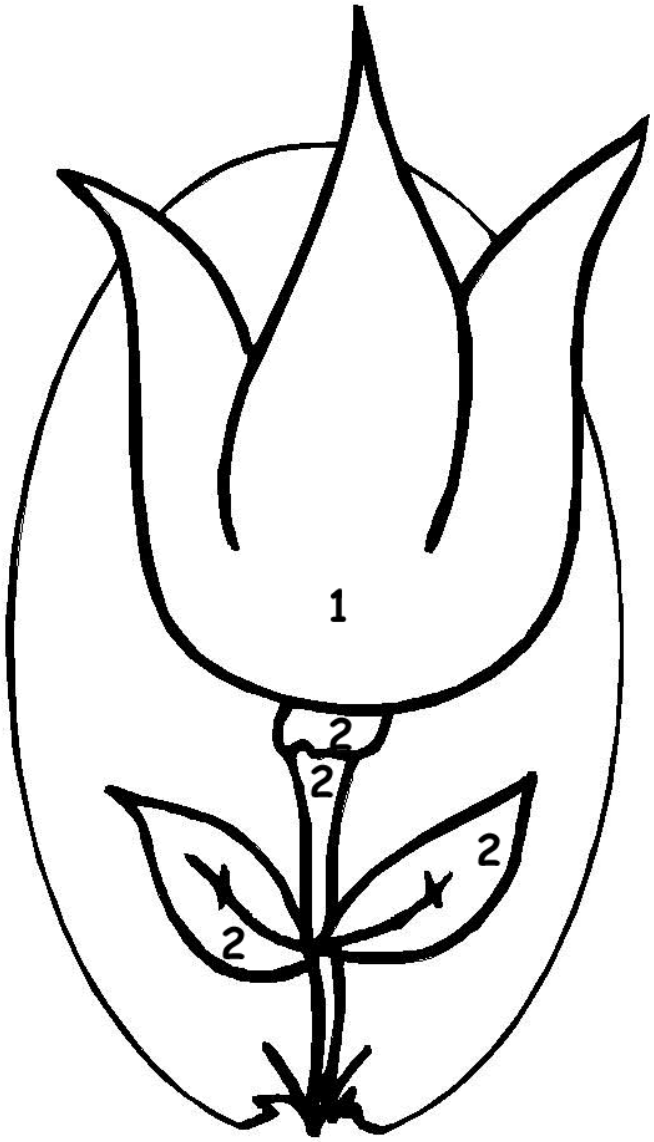

5					5
6	6				

	7			7	
				8	8

1 = Rautt 2 = Grænt