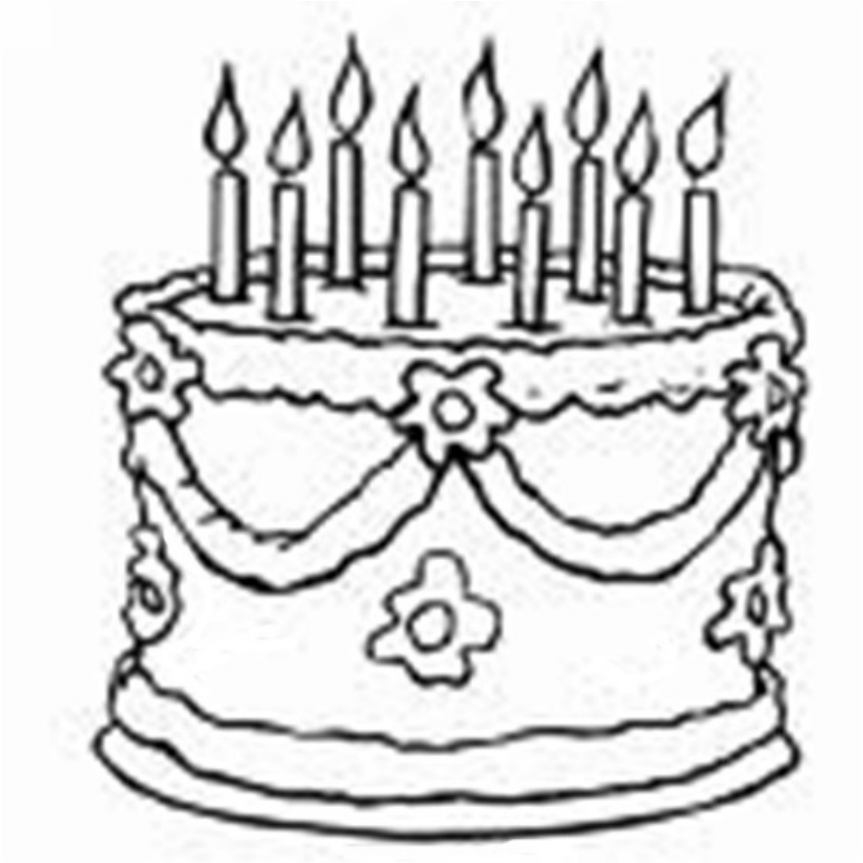

Litaðu myndina.

Hvað eru mörg ?

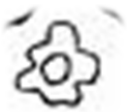 ☐ 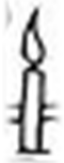 ☐

Stærðfræði

16

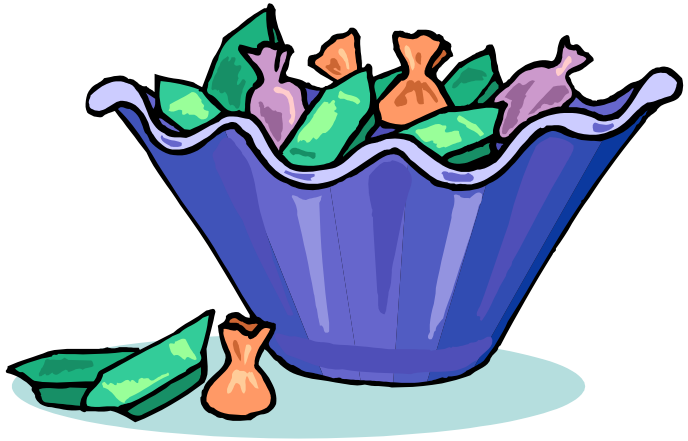

Nafn: _____

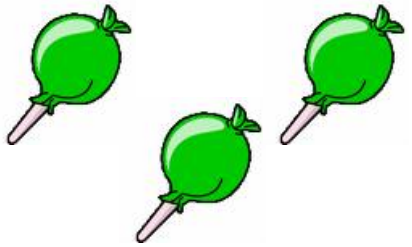

1 2 3 4 5 6 7 8

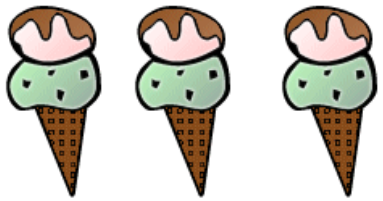

1 2 3 4 5 6 7 8

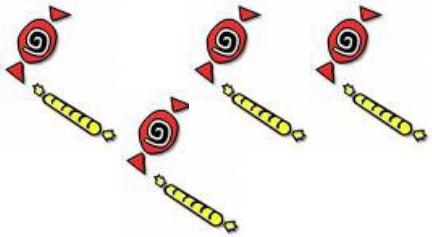

2 3 4 5 6 7 8 9 10

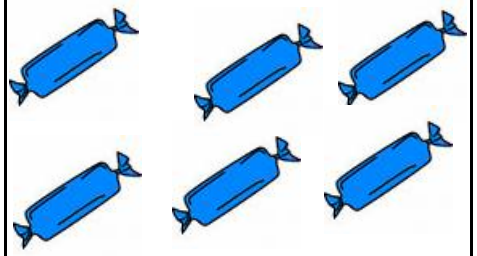

1 2 3 4 5 6 7 8

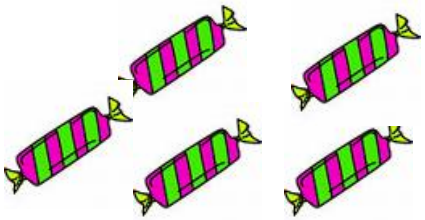

1 2 3 4 5 6 7 8

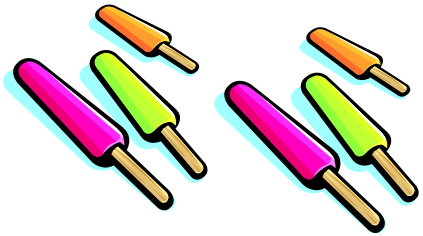

1 2 3 4 5 6 7 8

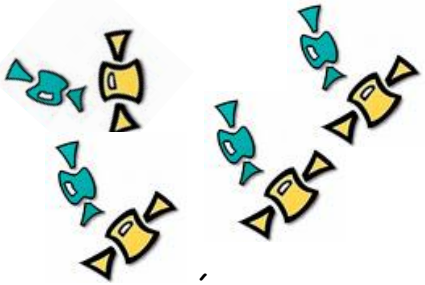

1 2 3 4 5 6 7 8

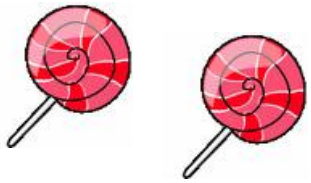

1 2 3 4 5 6 7 8 9

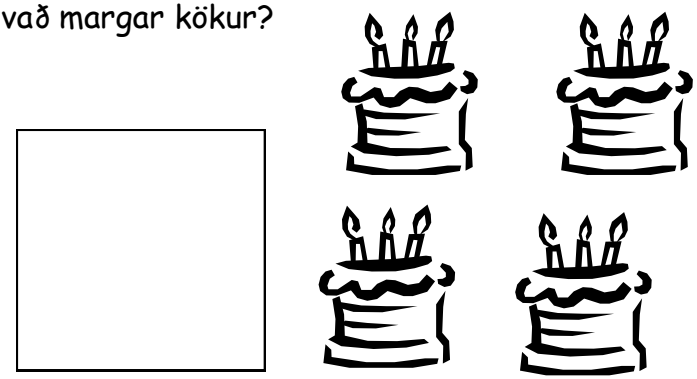

Hvað margar kökur?

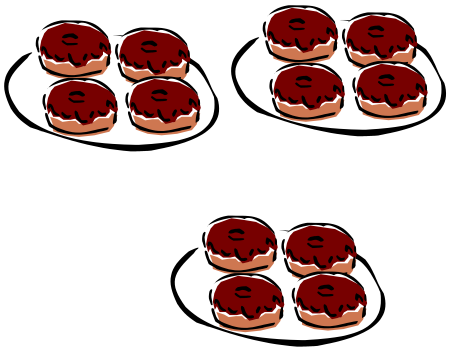

Hvað margar muffins?

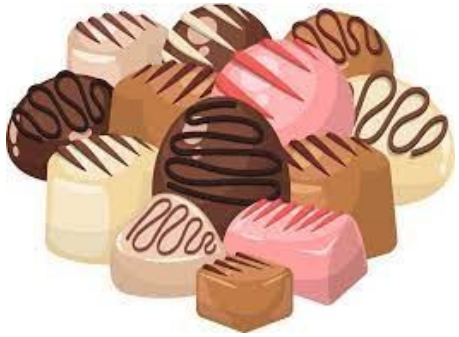

Hvað margir molar?

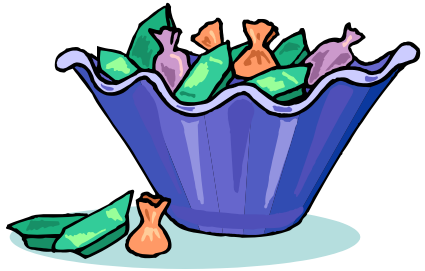

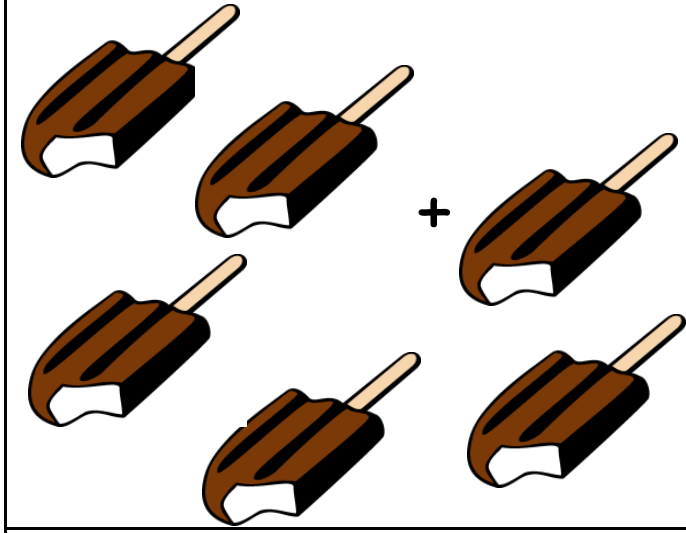

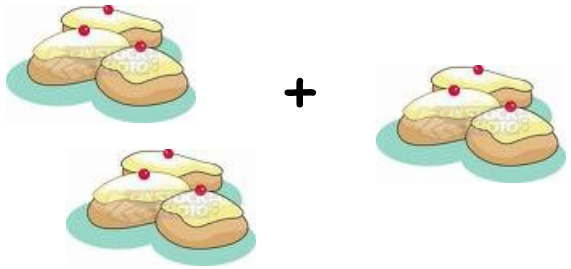

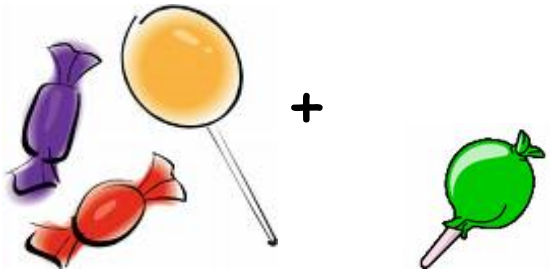

Hvað margir molar?

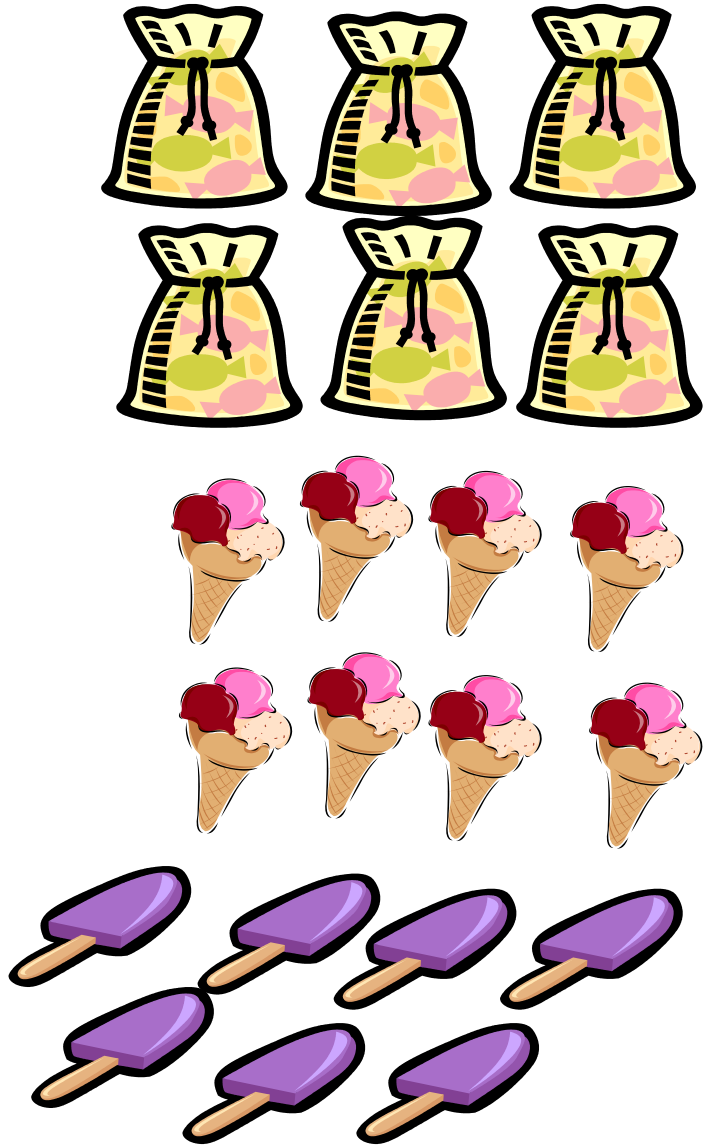

Paraðu saman tölu og mynd

7

8

6

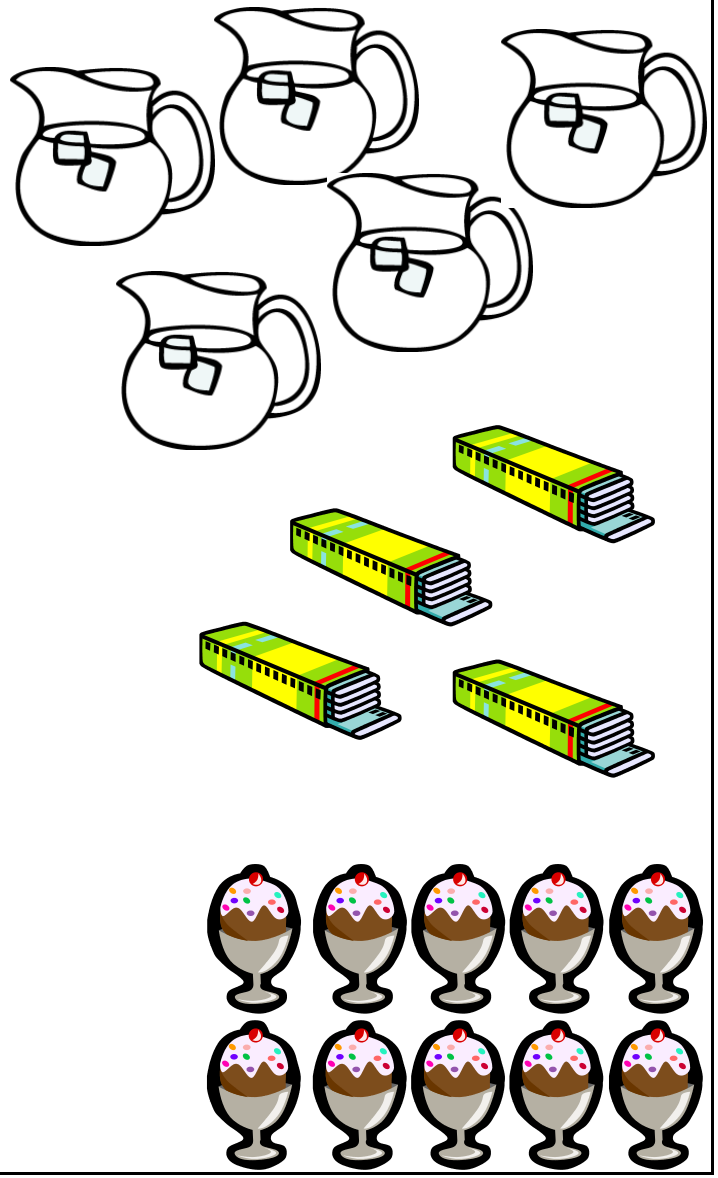

Paraðu saman tölu og mynd

4

10

5