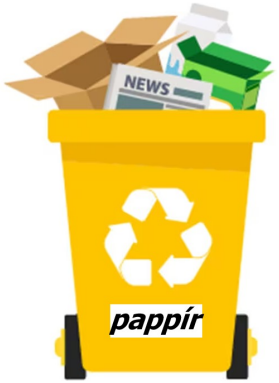

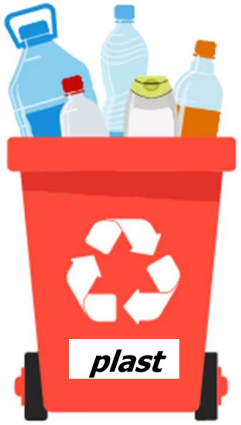

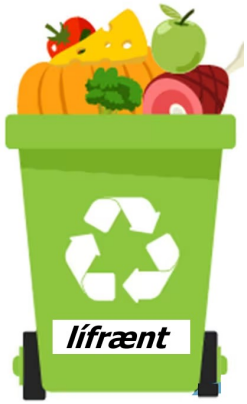

Flokkaðu rétt

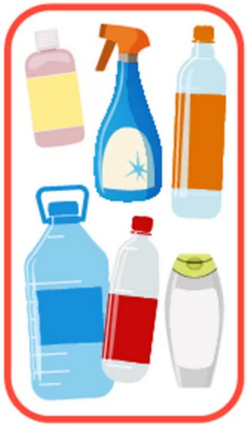

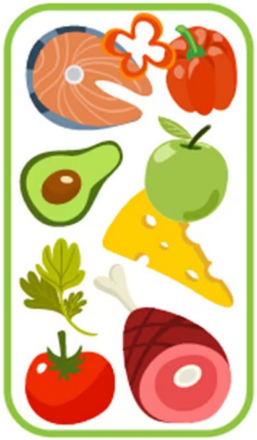

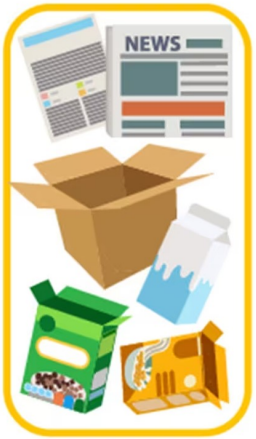

Stærðfræði

17

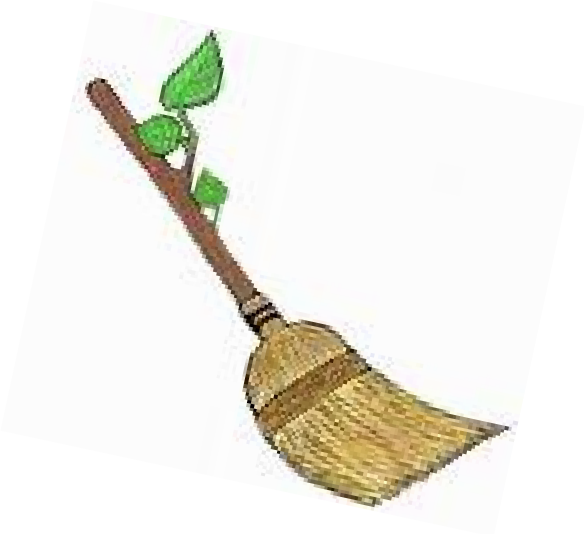

Nafn: _____

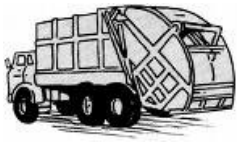

1 2 3 4 5 6 7 8

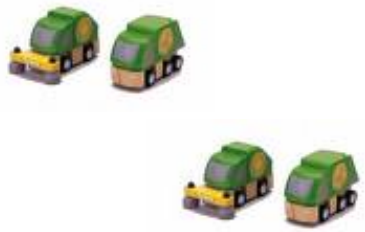

1 2 3 4 5 6 7 8

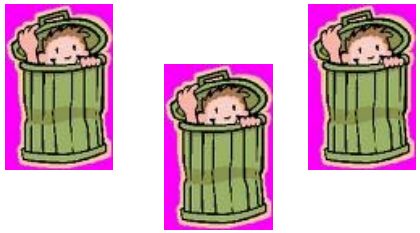

1 2 3 4 5 6 7 8 9

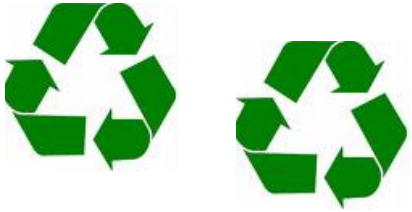

1 2 3 4 5 6 7 8

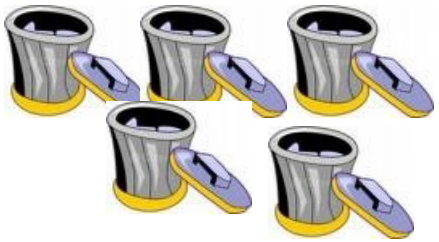

1 2 3 4 5 6 7 8

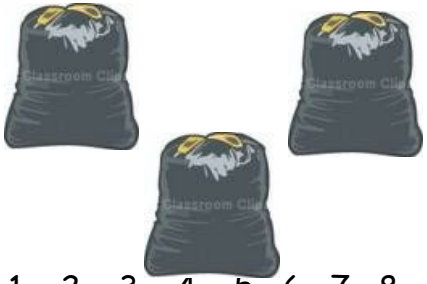

1 2 3 4 5 6 7 8

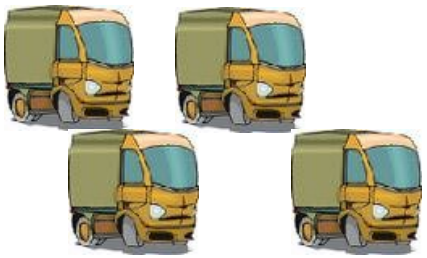

1 2 3 4 5 6 7 8

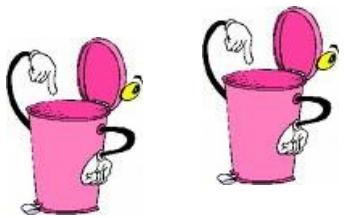

2 3 4 5 6 7 8 9

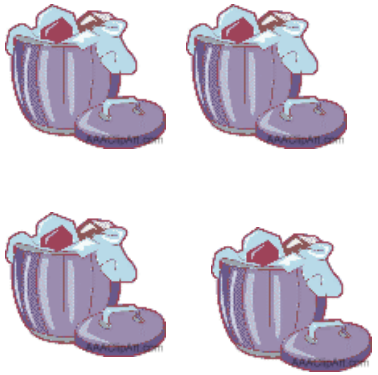

Hvað margar tunnur?

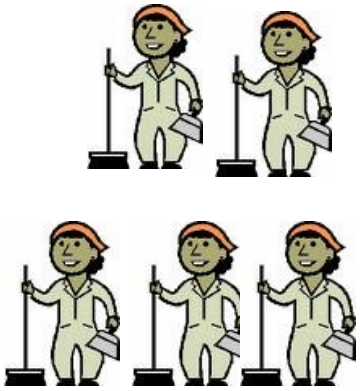

Hvað margar ?

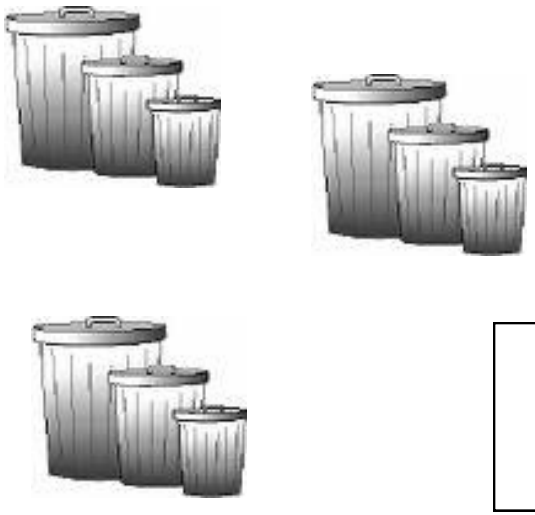

Hvað margar tunnur?

Hvað margar tunnur?

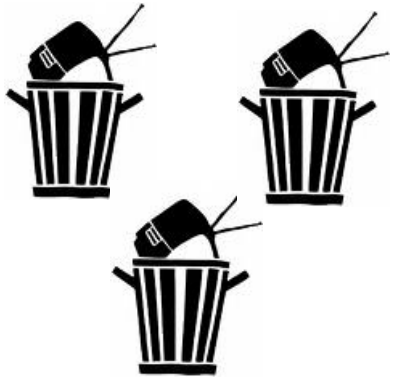

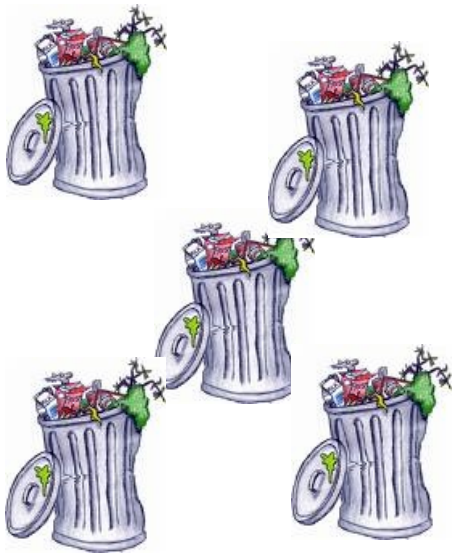

+ = _____

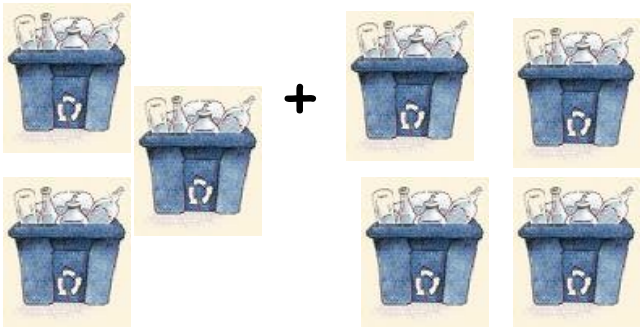

+ = _____

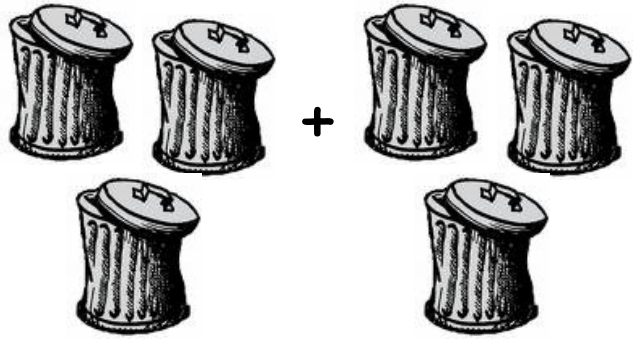

+ = _____

Paraðu saman tölu og mynd

7

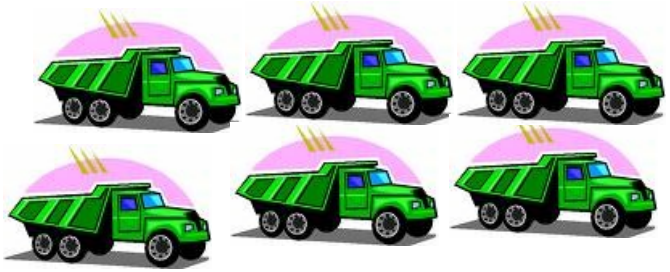

9

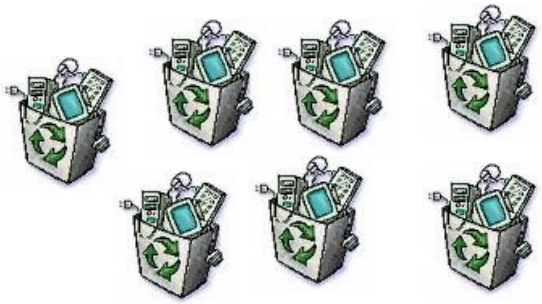

6

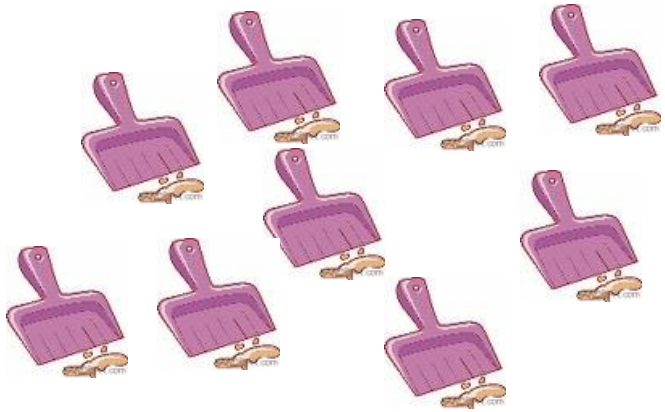

Paraðu saman tölu og mynd

2

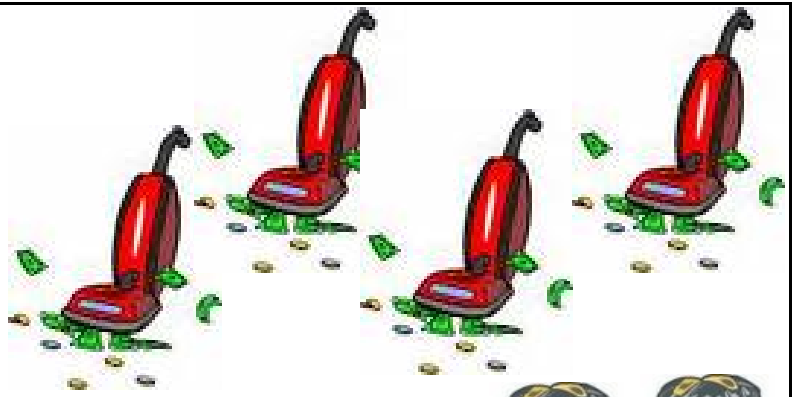

8

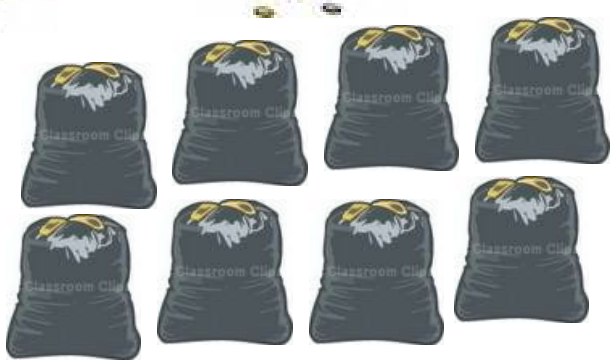

4

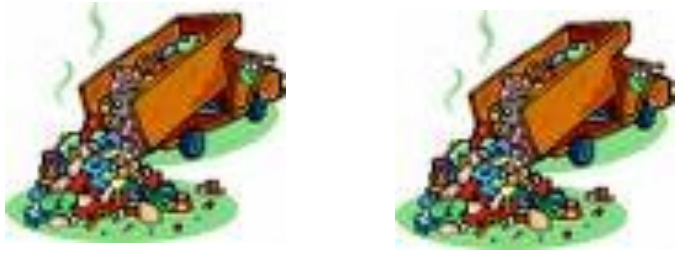